CHAPTER- 2
Numbers 2 from One to Nine

EXERCISES:

Q.1 **As many as**

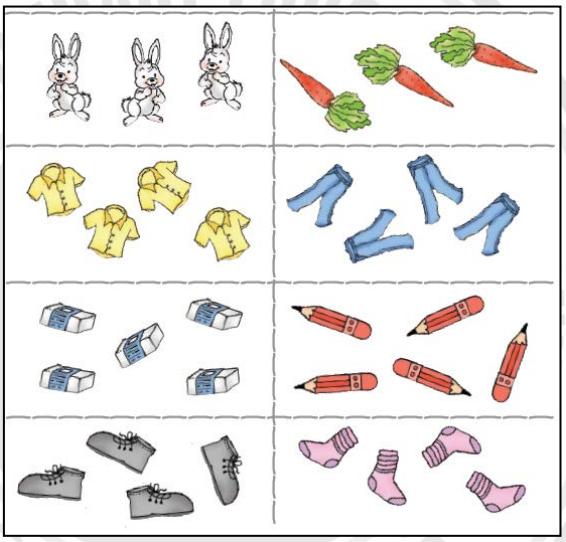

Ans.

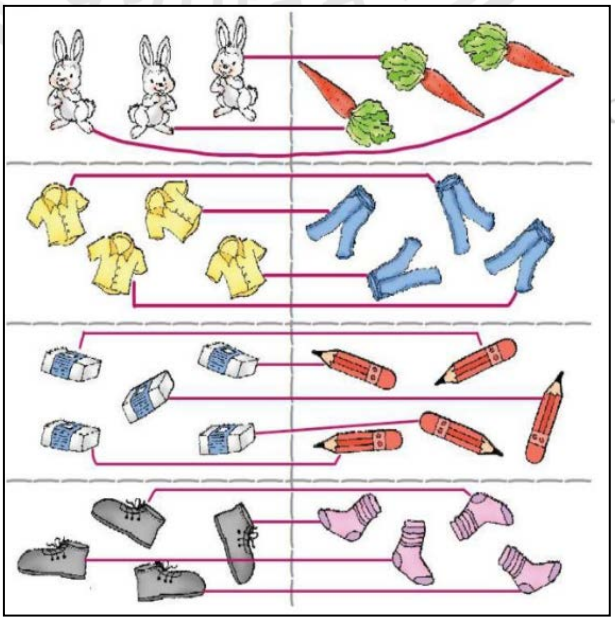

Q.2 More or less

Tick(✓) more.

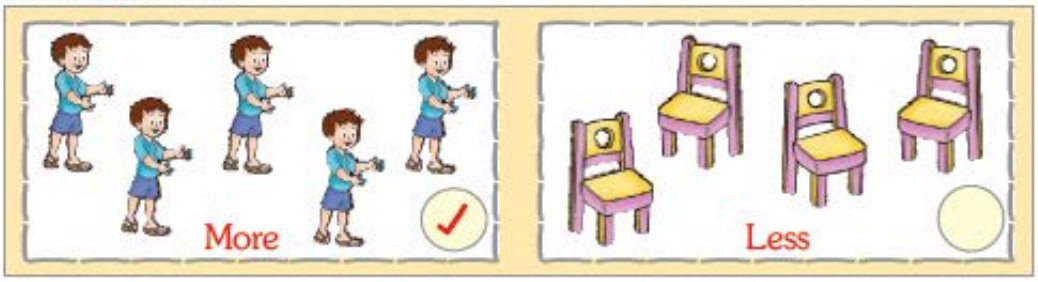

Tick(✓) more.

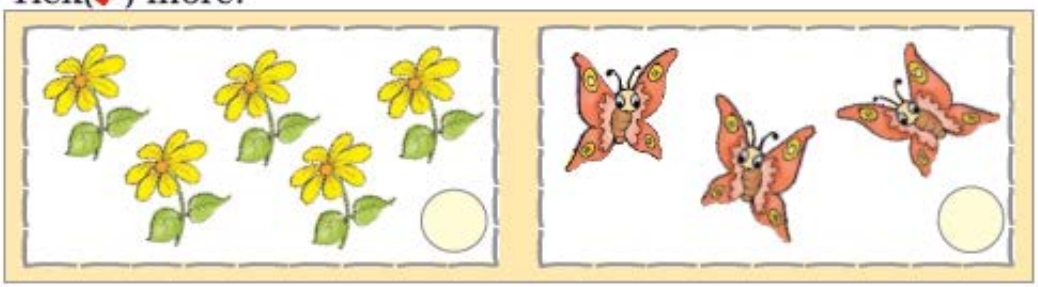

Tick(✓) less.

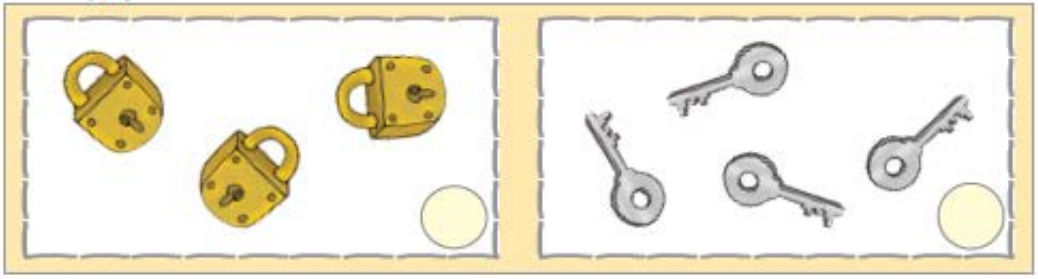

Tick(✓) more.

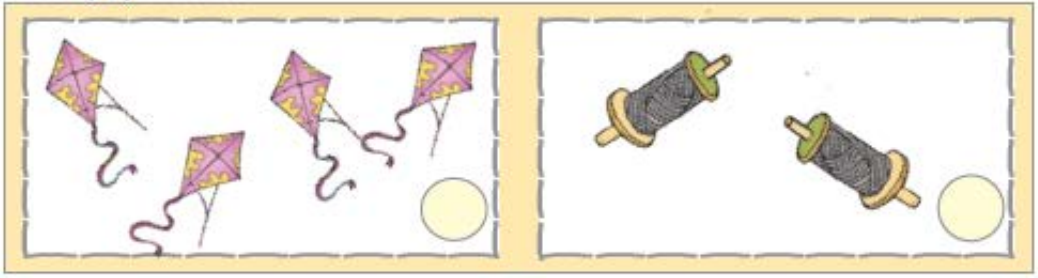

Ans.

Tick(✓) more.

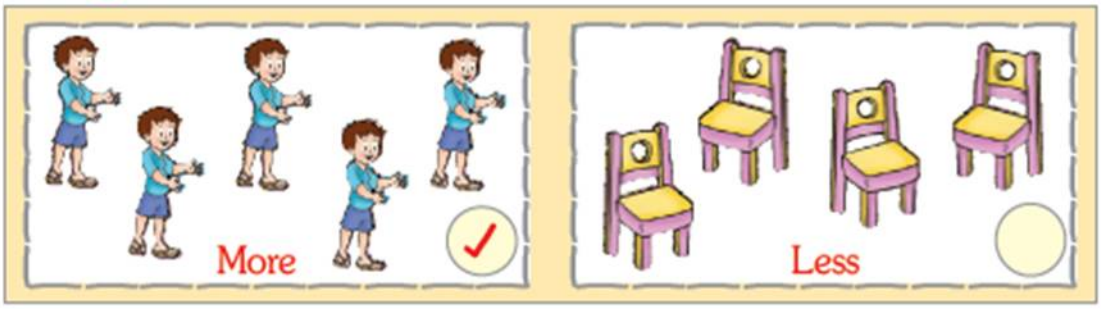

Tick(✓) more.

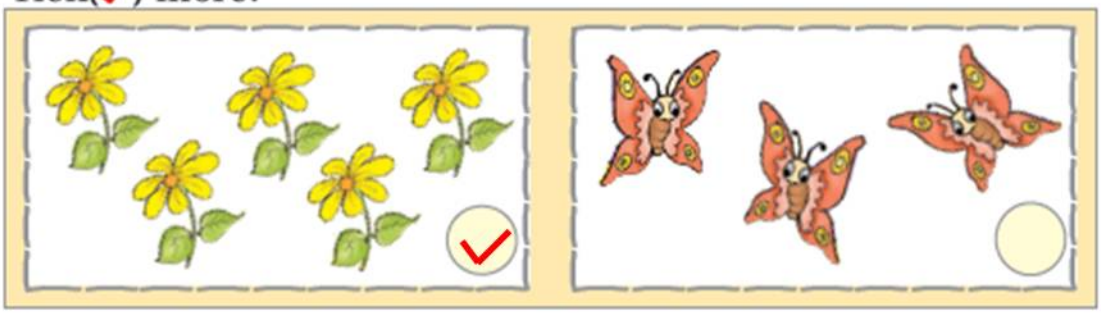

Tick(✓) less.

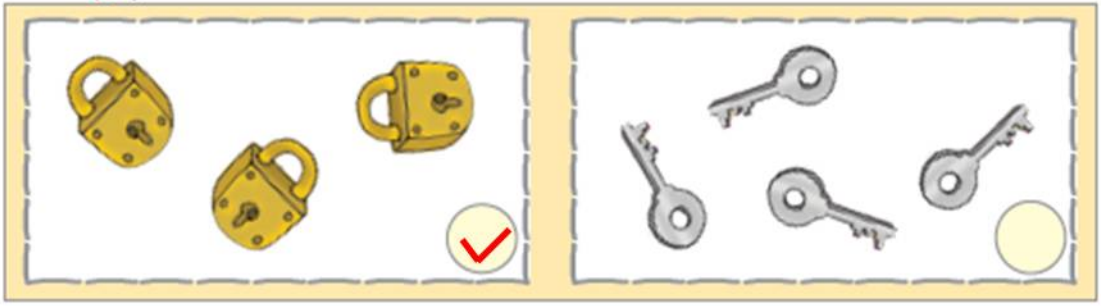

Tick(✓) more.

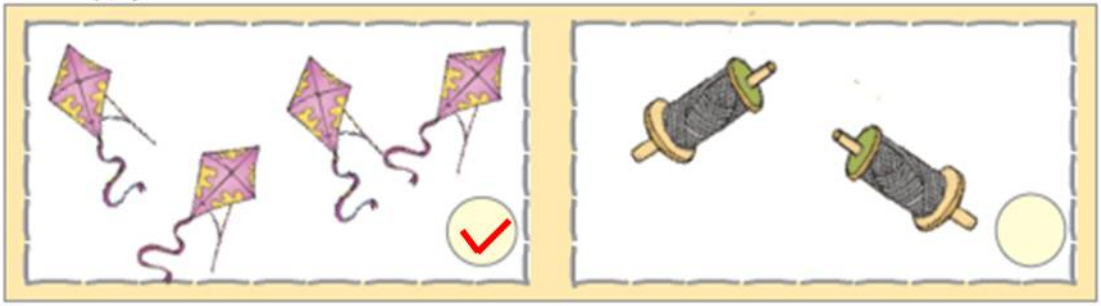

Q.3 Count and Match

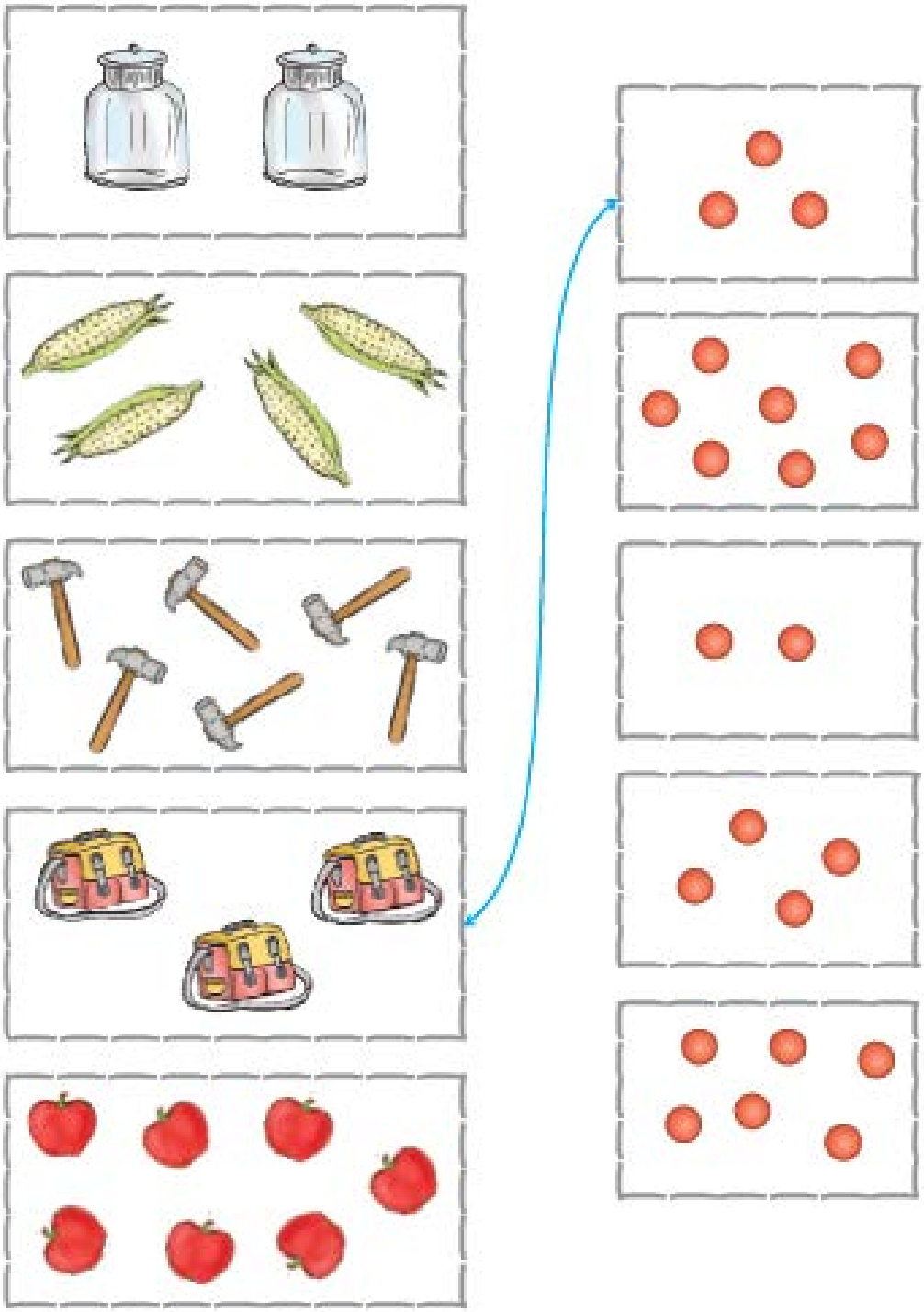

Ans.

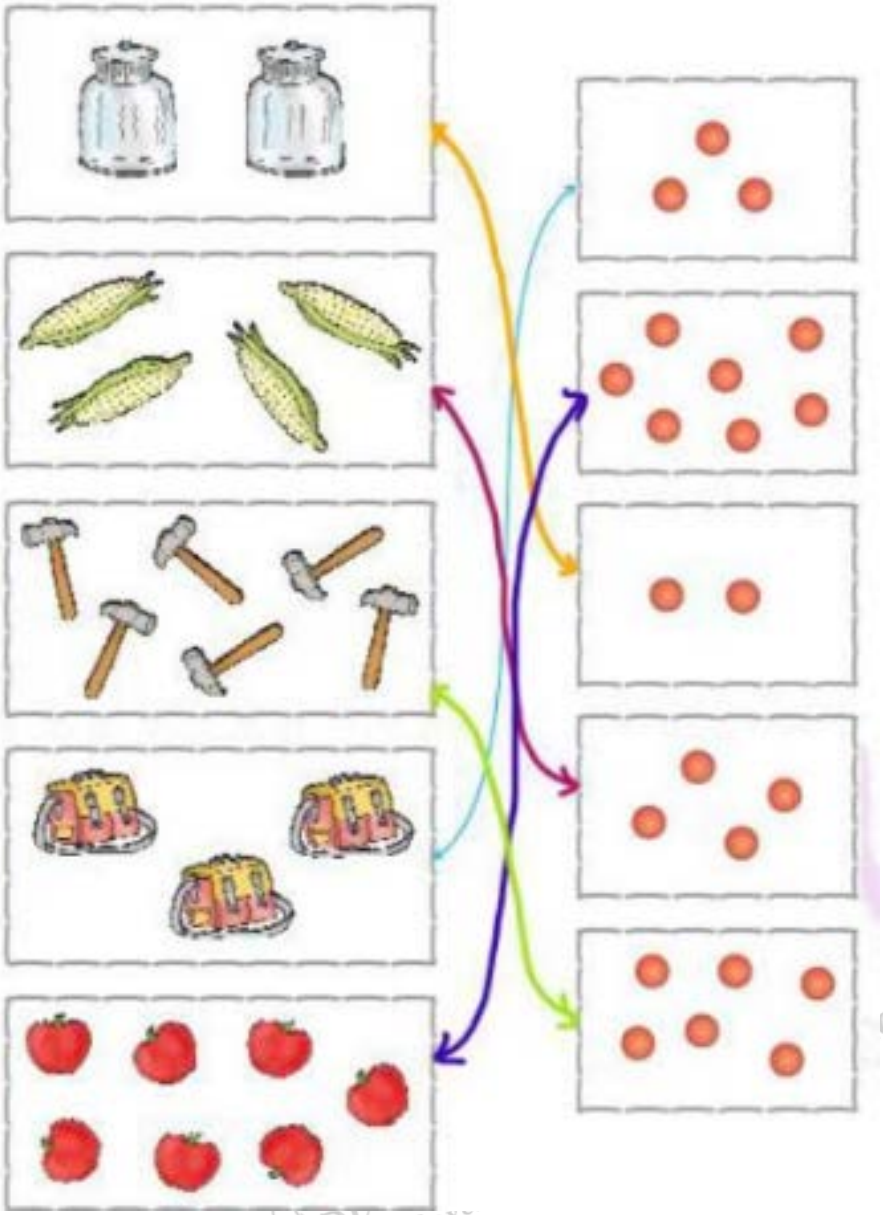

Q.4

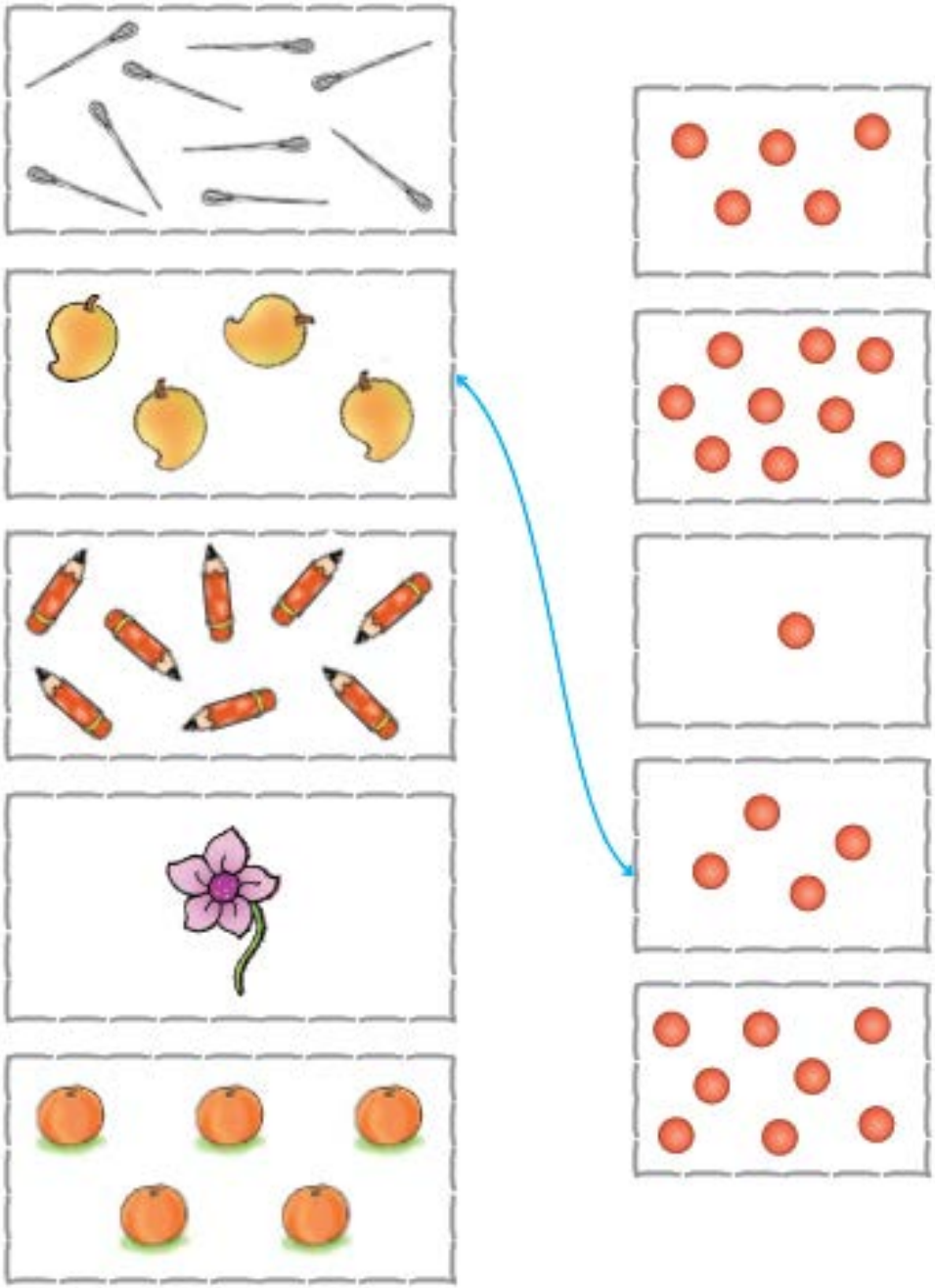

Count and match

(5)

Ans.

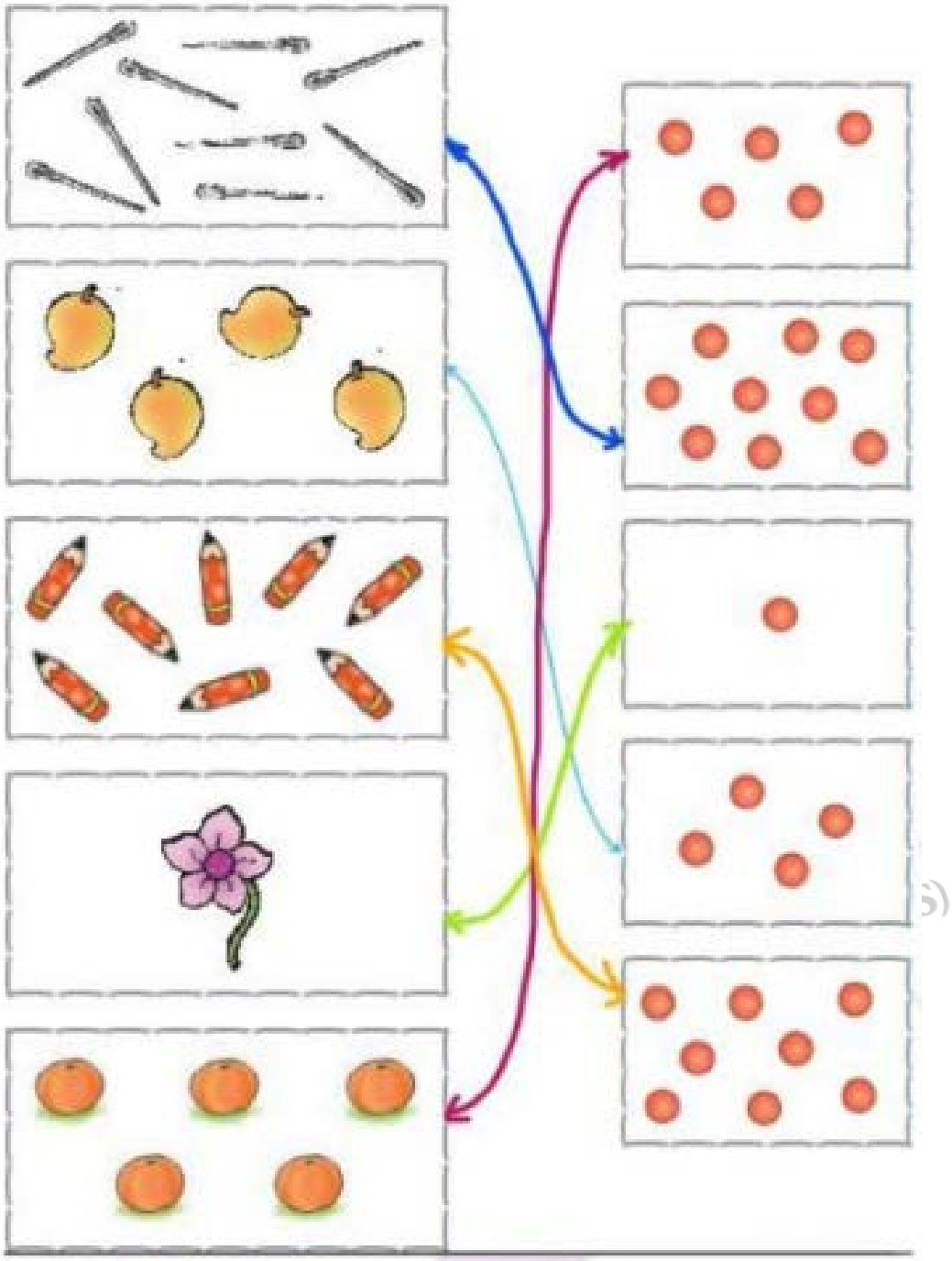

Q.5 One

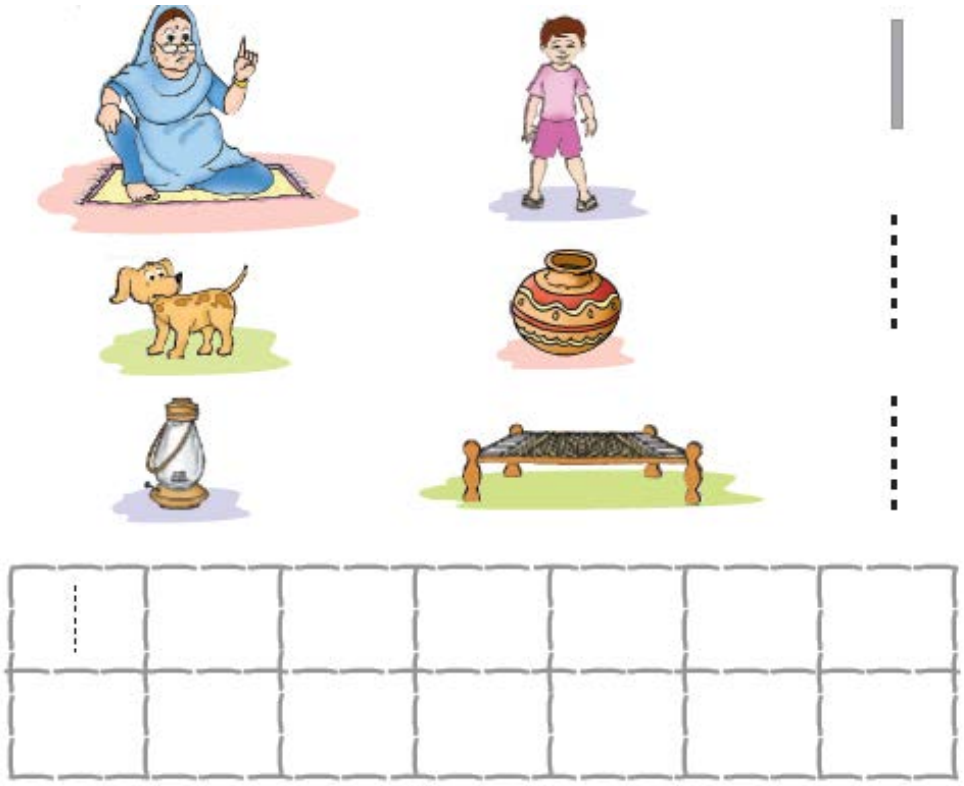

Ans.

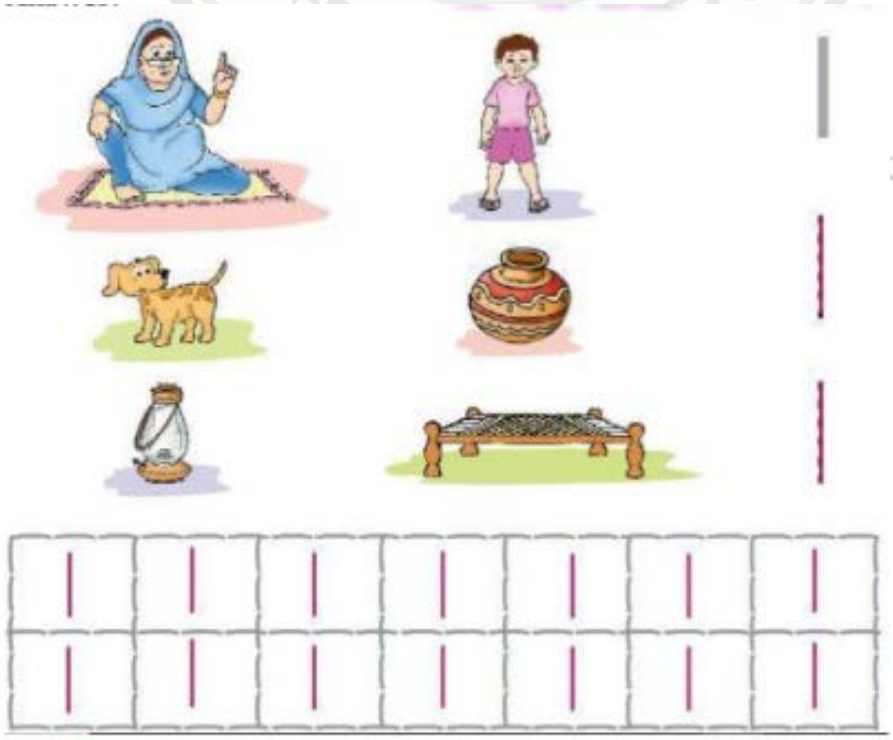

Q.6 Two

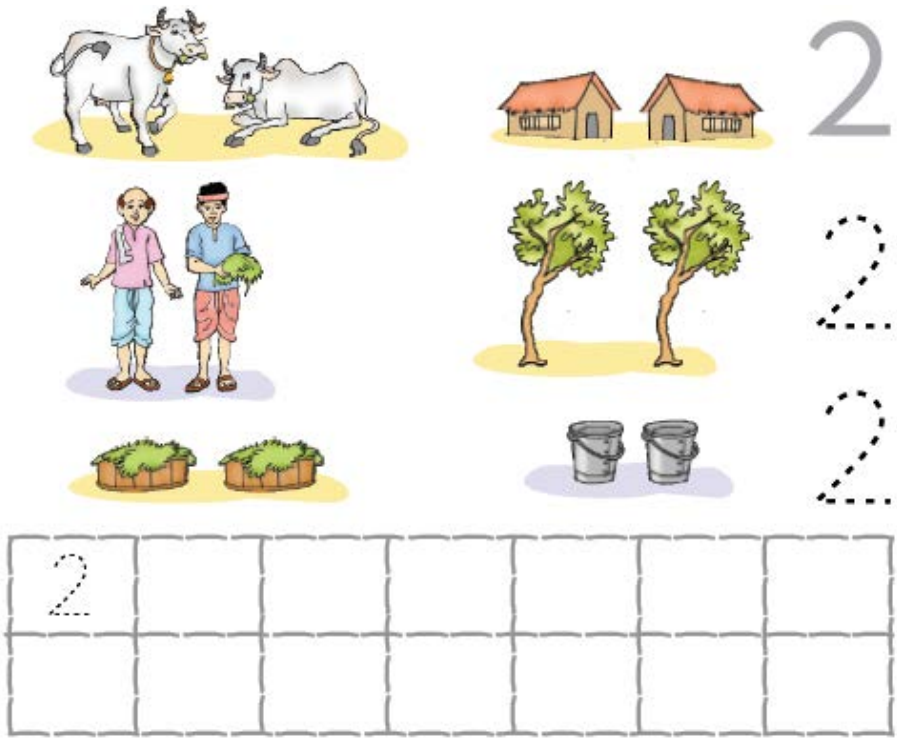

Ans

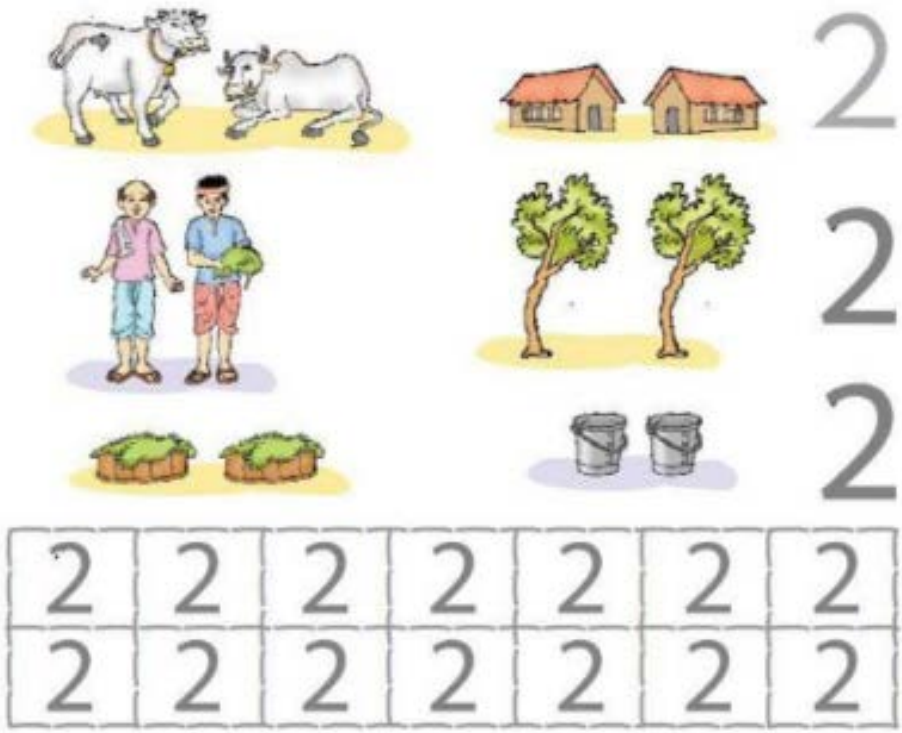

.

Q.7 Three

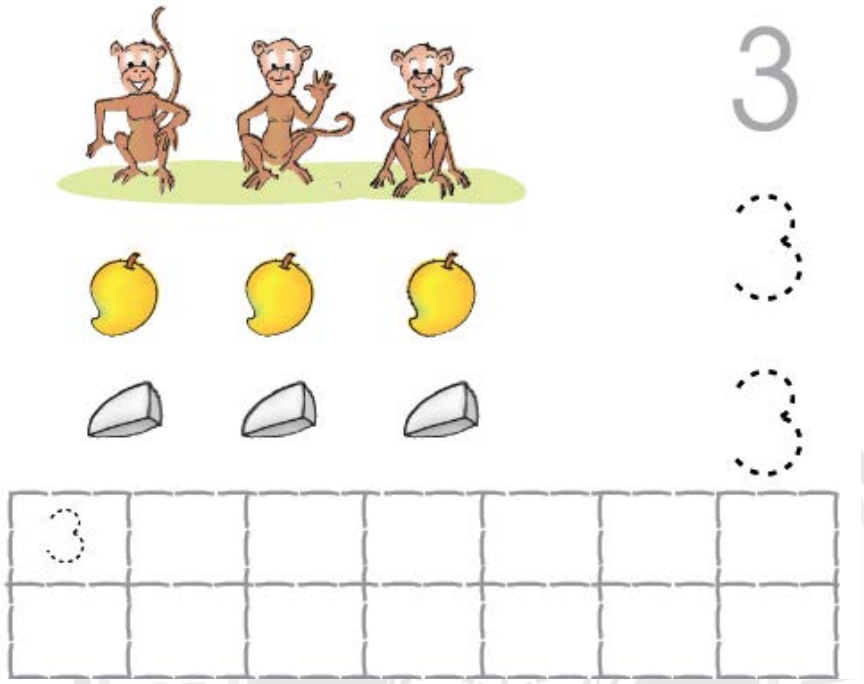

Ans.

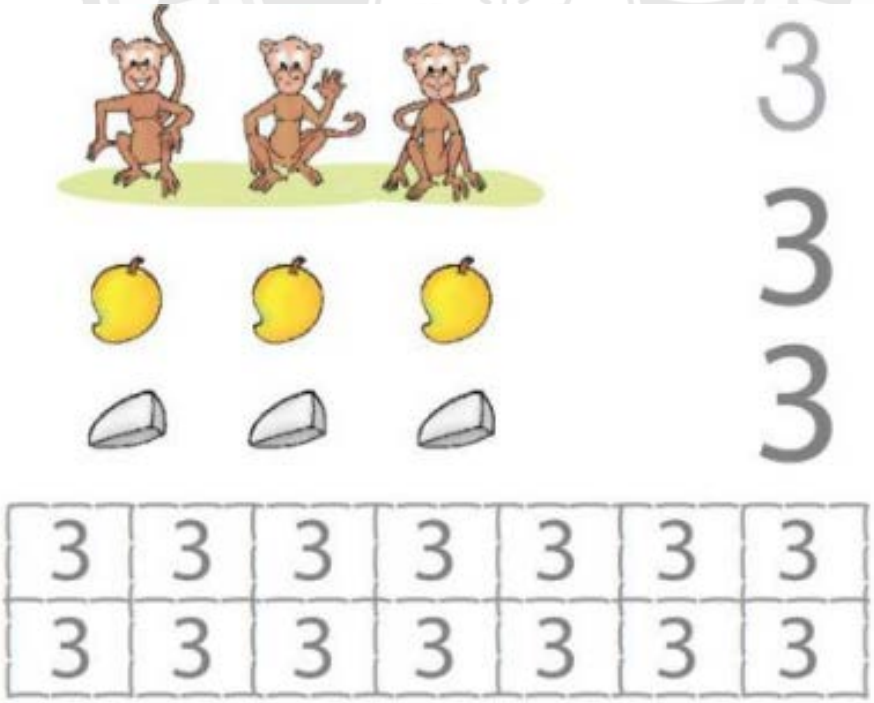

Q.8 Four

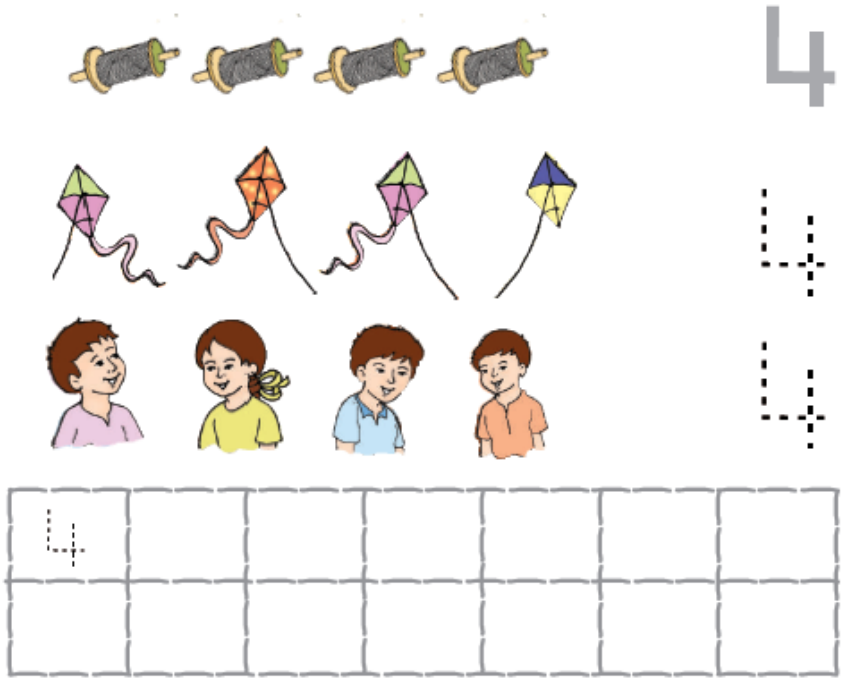

Ans.

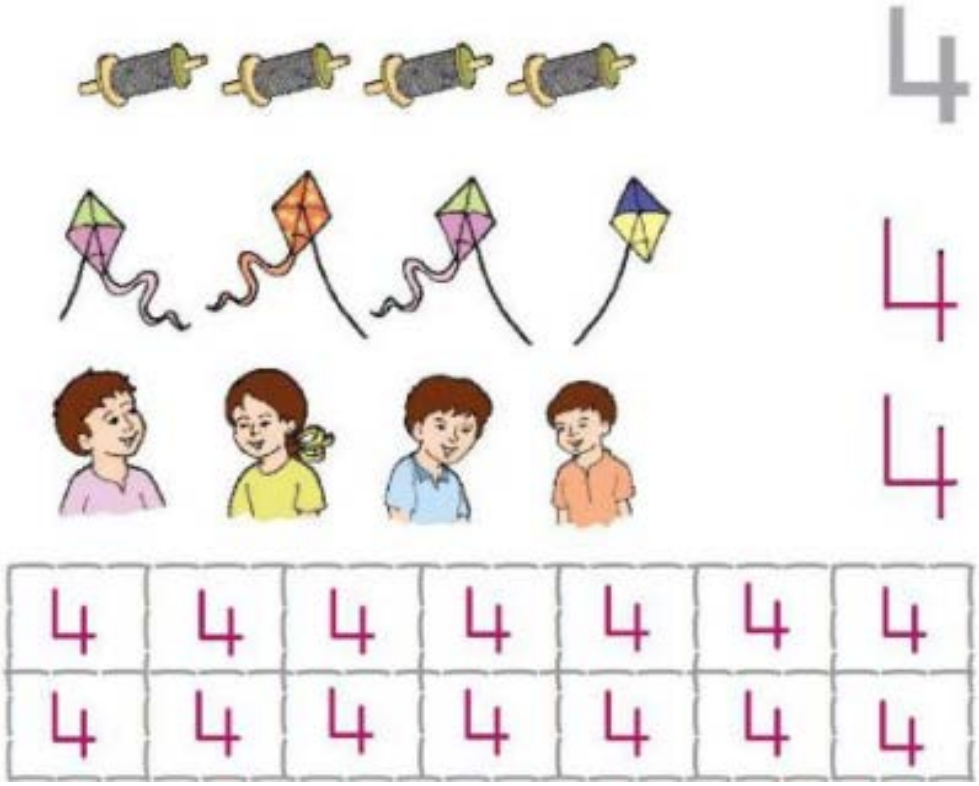

Q.9 Five

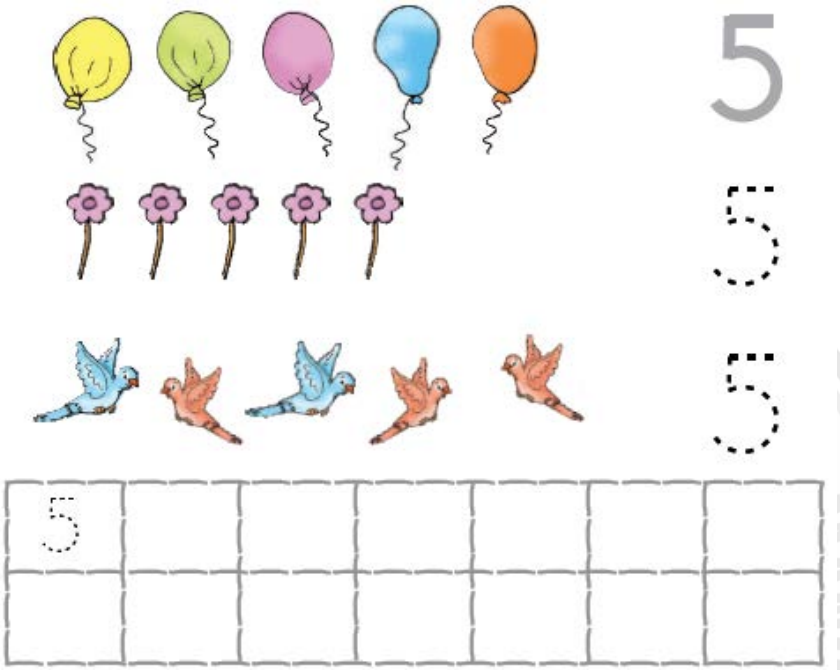

Ans.

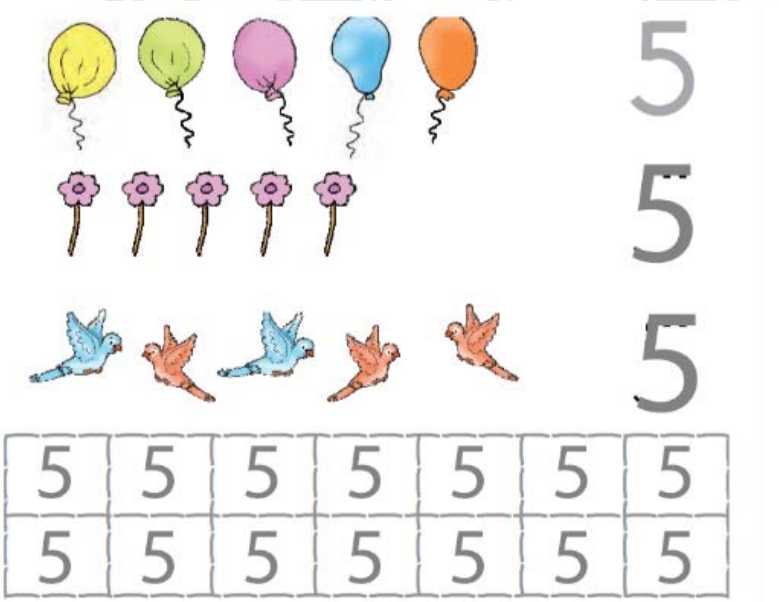

Q.10. Count and match

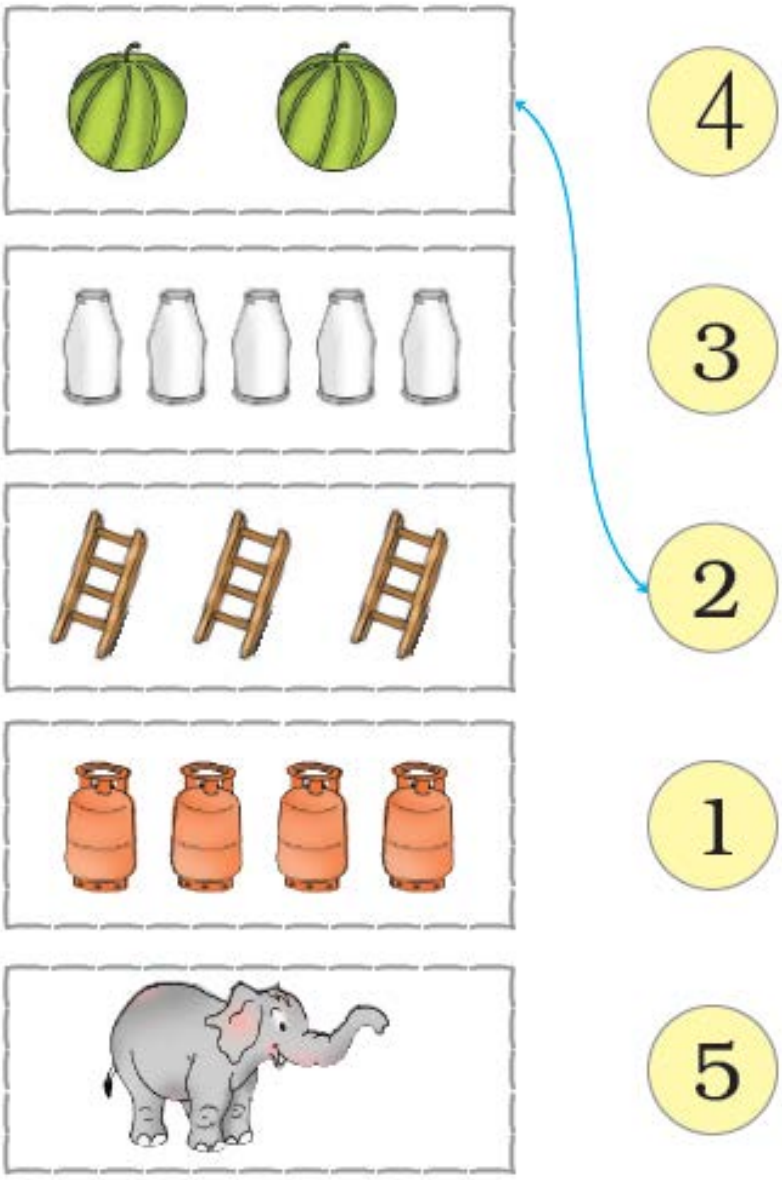

DEPARTMENT
Government of Ma
EDUCATION (S)

Ans.

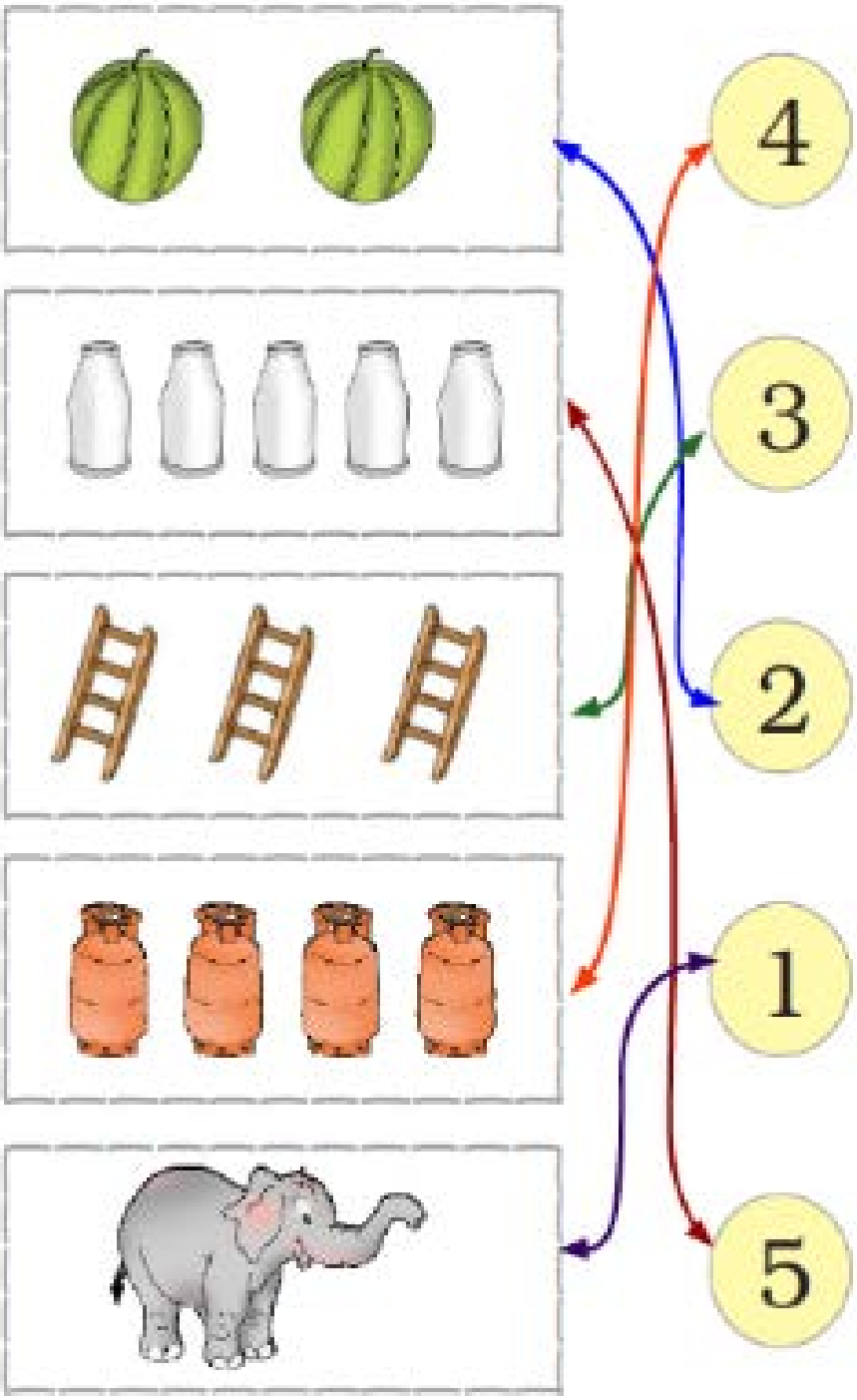

Q.11 Make a groups of

4 bottles

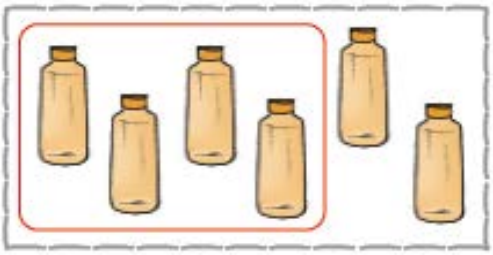

3 Trees

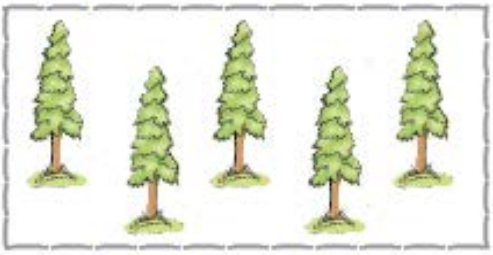

2 Drums

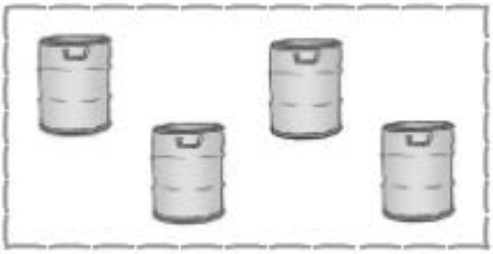

5 Lanterns

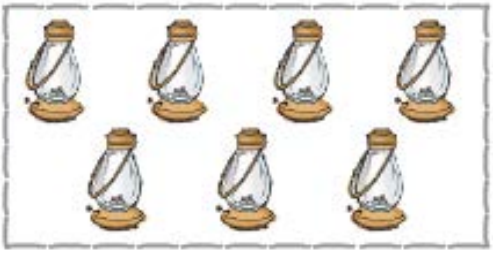

DEPARTMENT OF EDUCATION (S)
Government of Manipur

Ans.

4 bottles

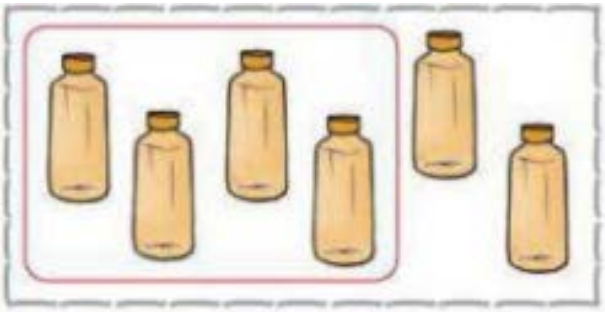

3 Trees

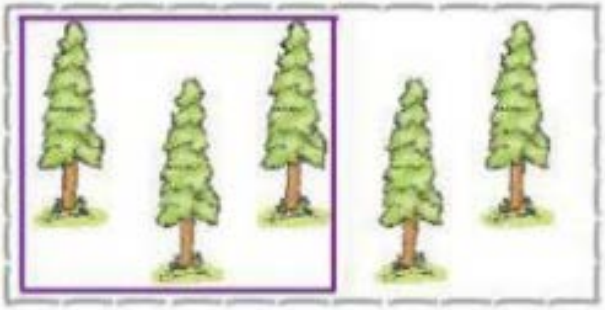

2 Drums

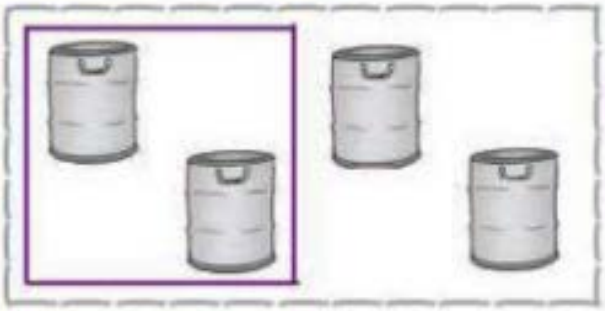

5 Lanterns

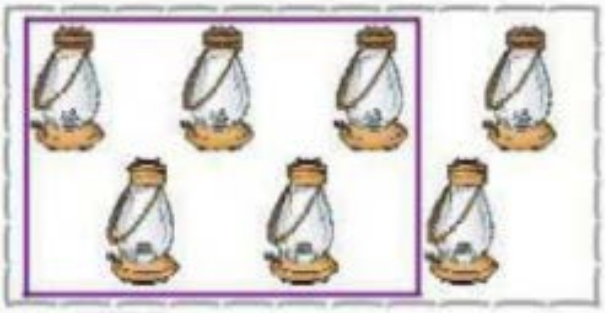

Q.12

Colour 5 balloons

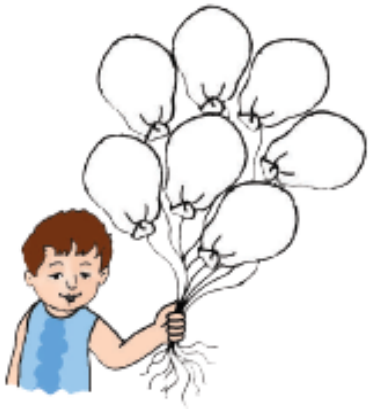

Colour 4 flowers

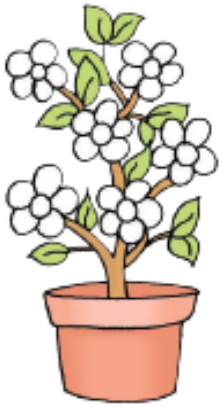

Colour 2 trees

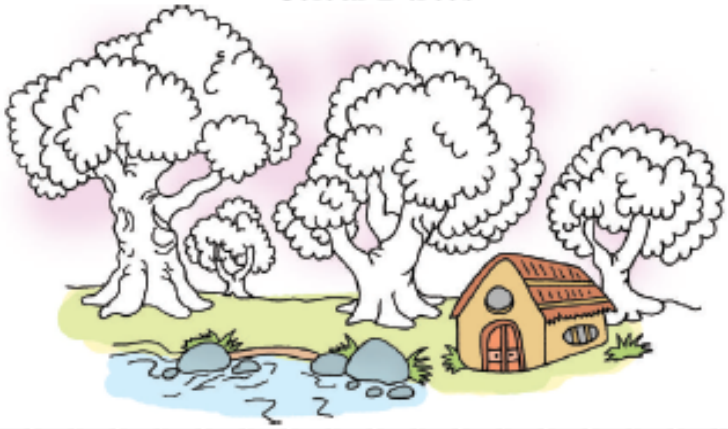

Colour 3 boats

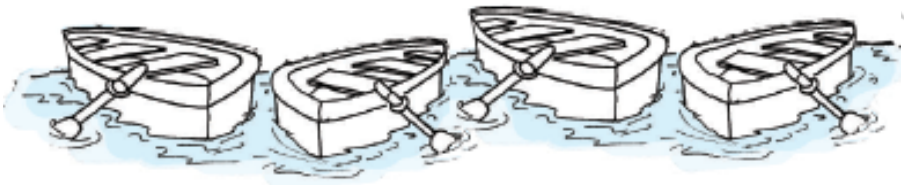

Ans.

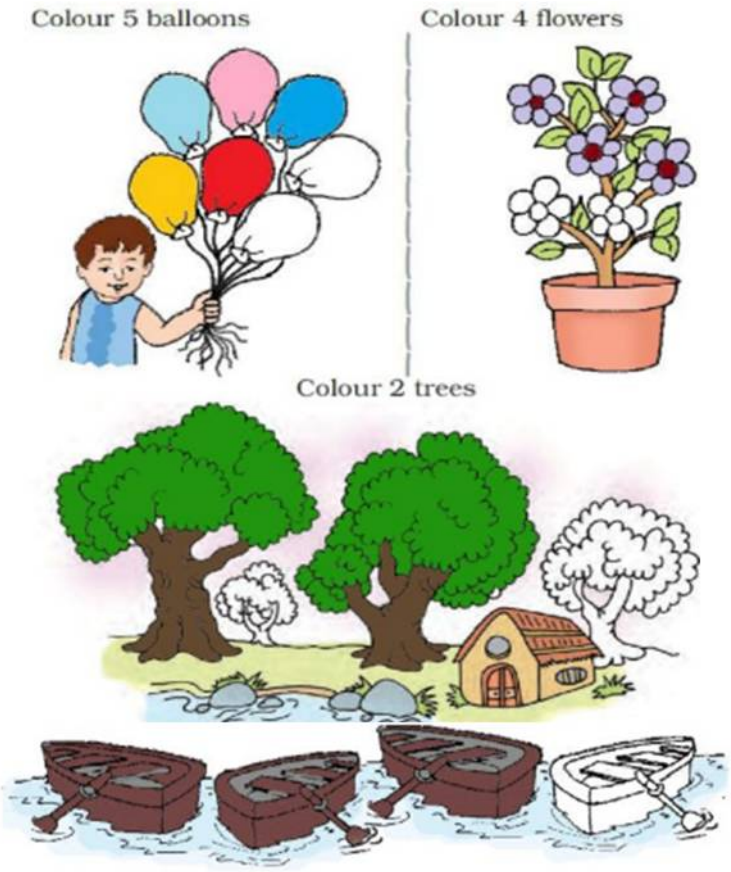

Q.13 Six

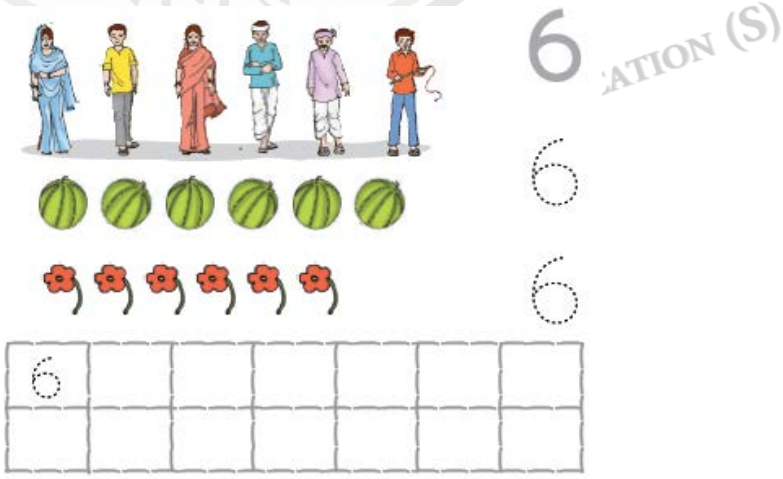

Ans.

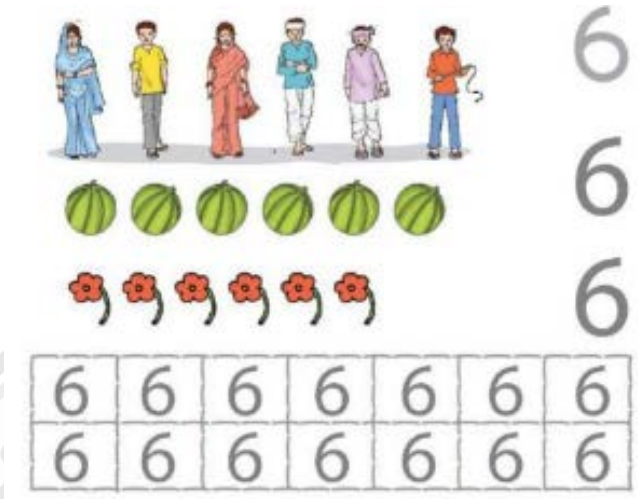

Q.14 Seven

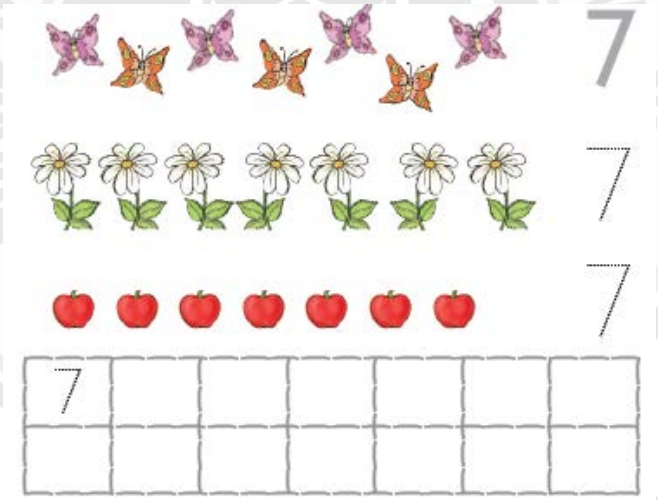

Ans.

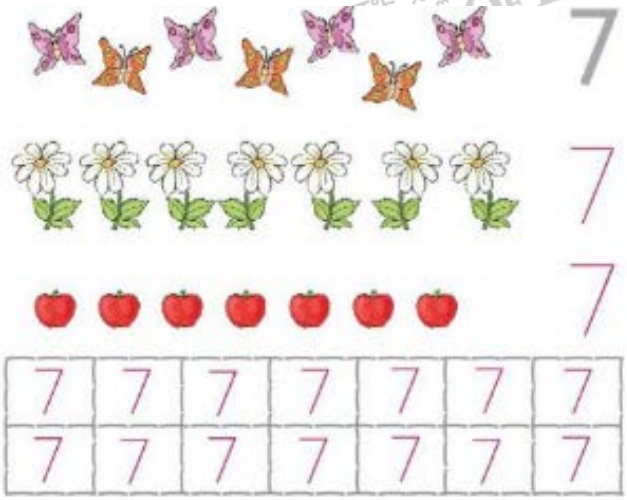

Q.15Eight

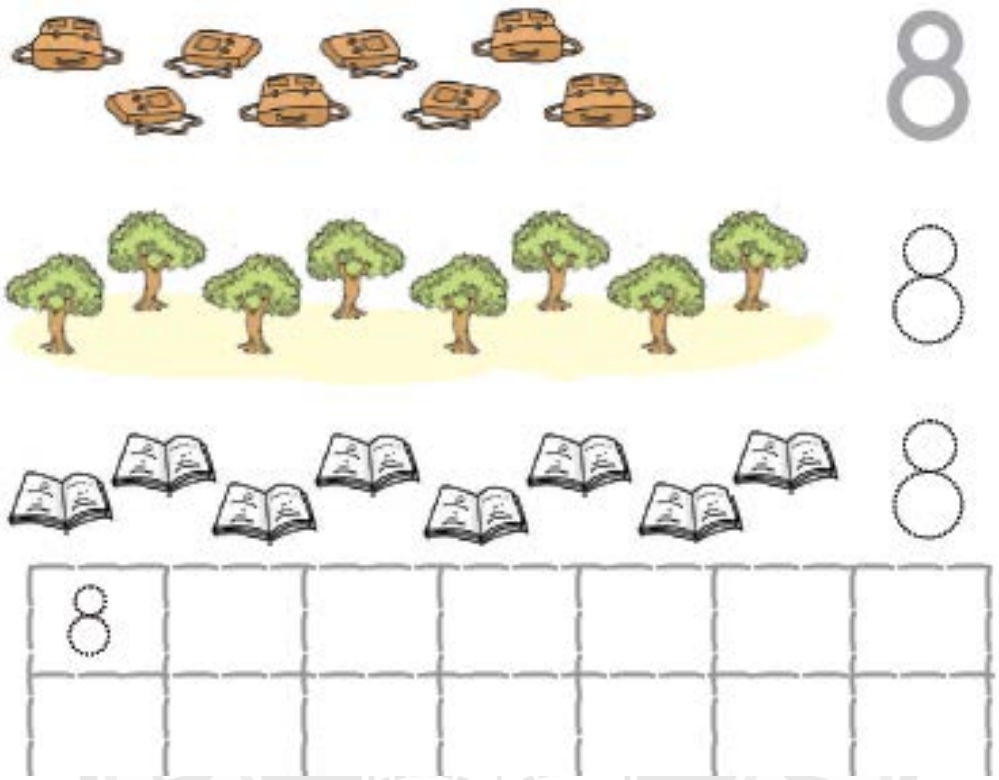

Ans.

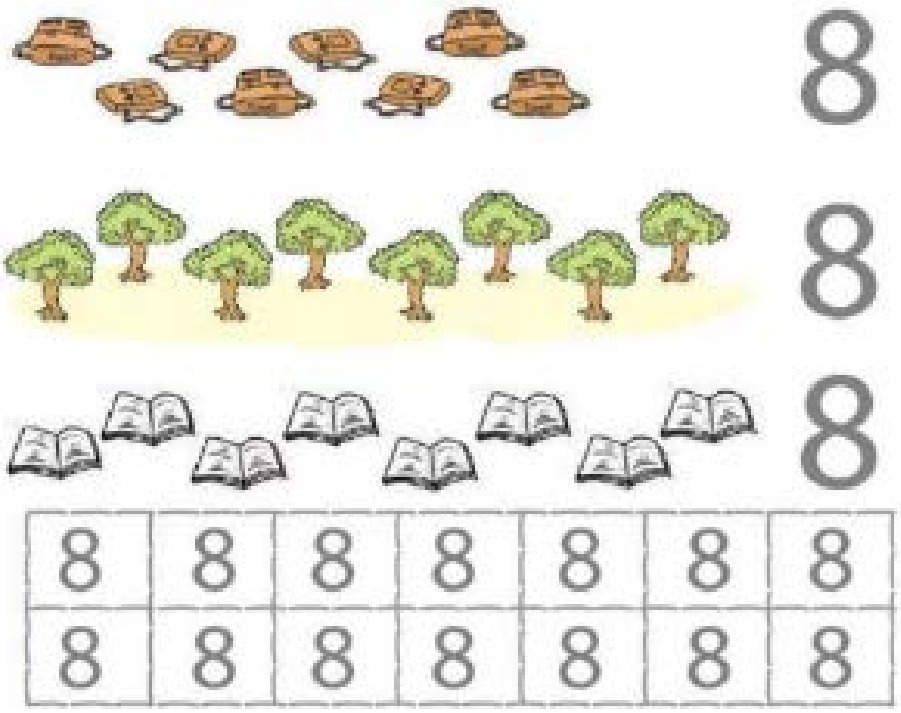

Q.16 Nine

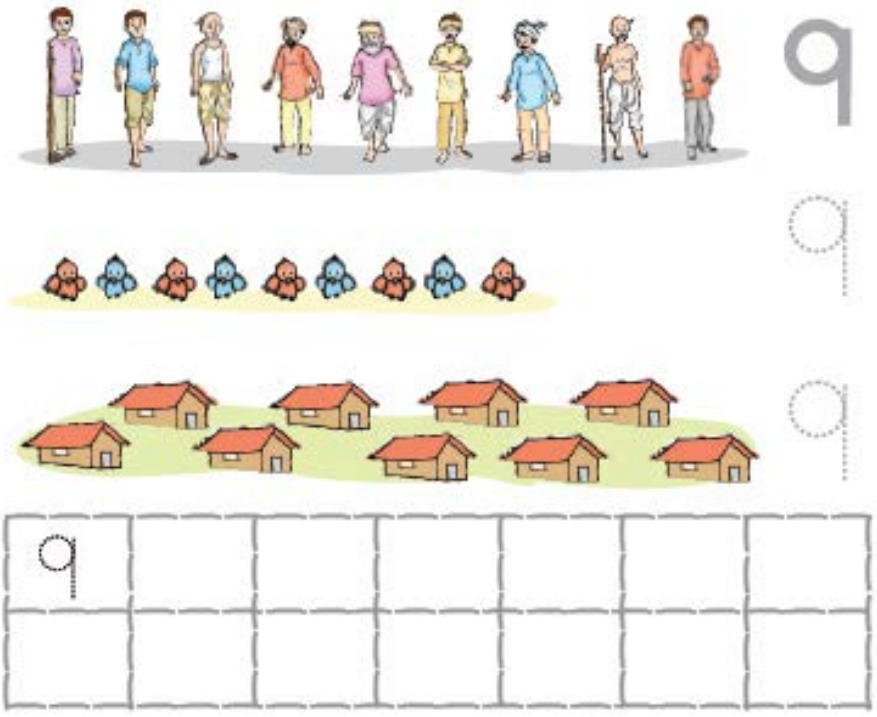

Ans.

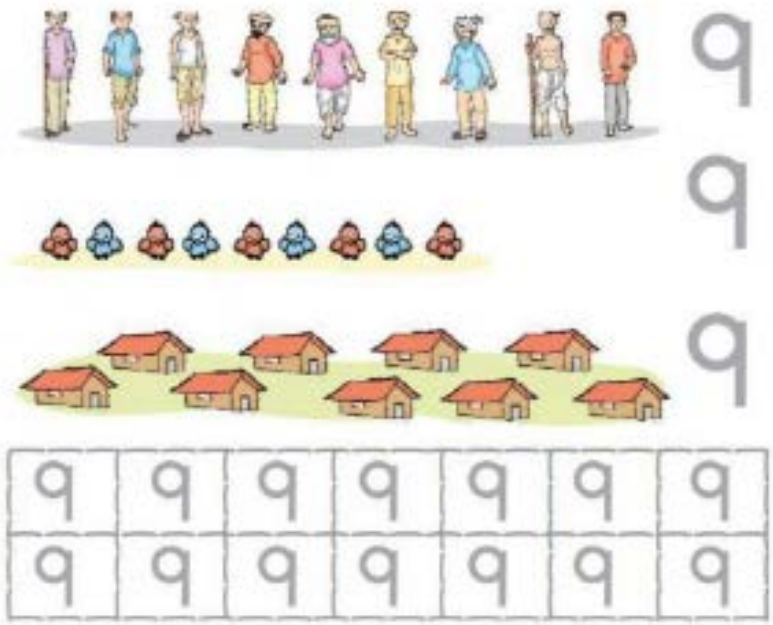

Q.17 Count and match

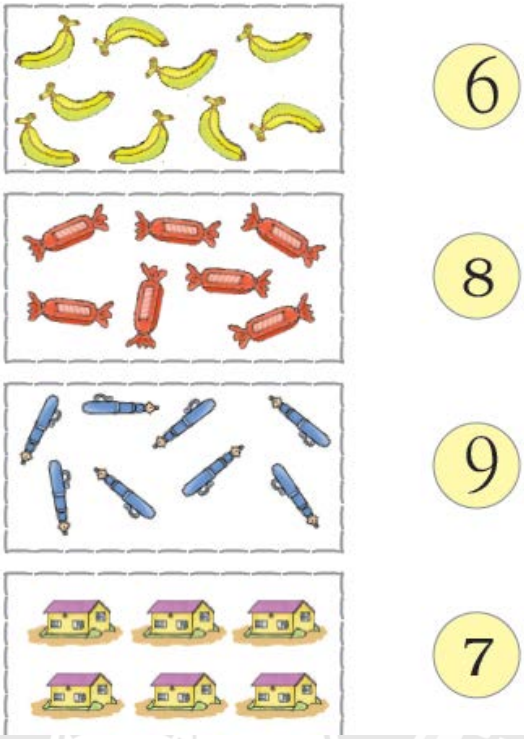

Ans.

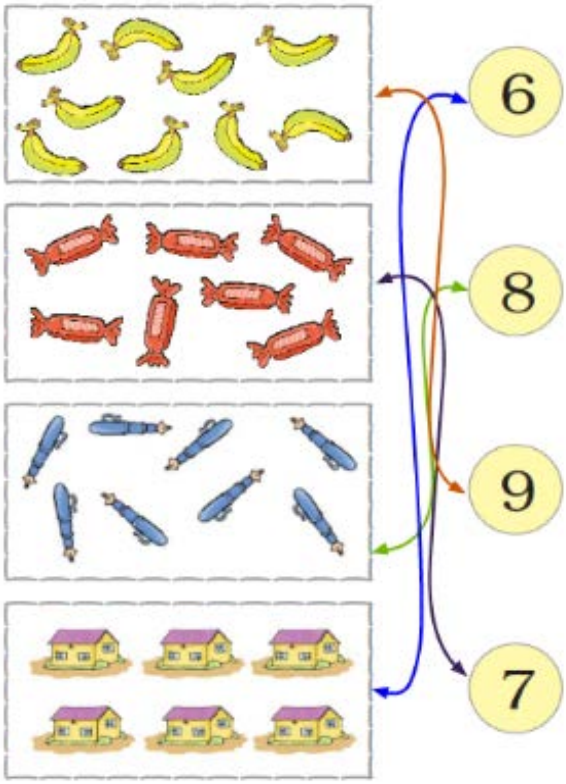

Q.18 Make a group

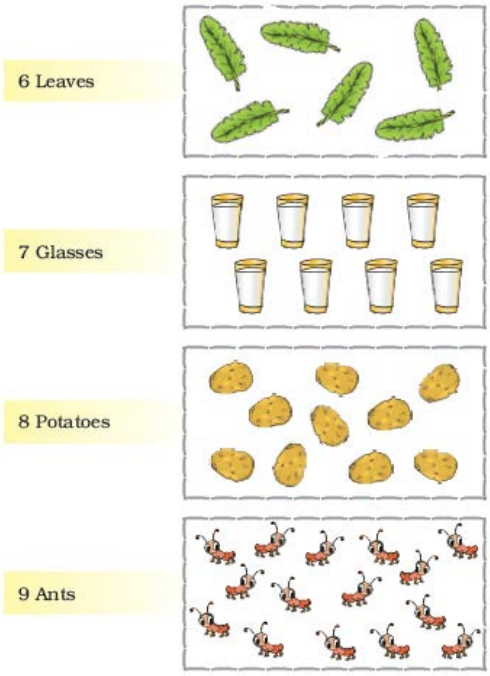

Ans.

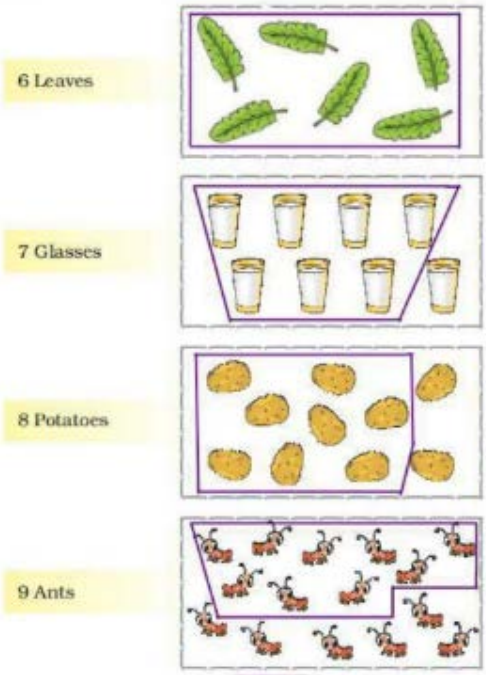

BOARD OF EDUCATION, MANIPUR
DEPARTMENT OF EDUCATION (S)
Government of Manipur

Q.19 Match the numbers with the pictures.

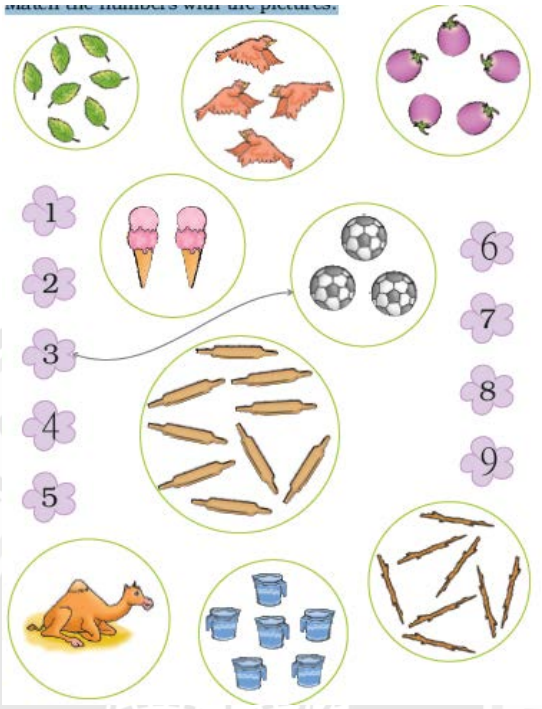

Ans.

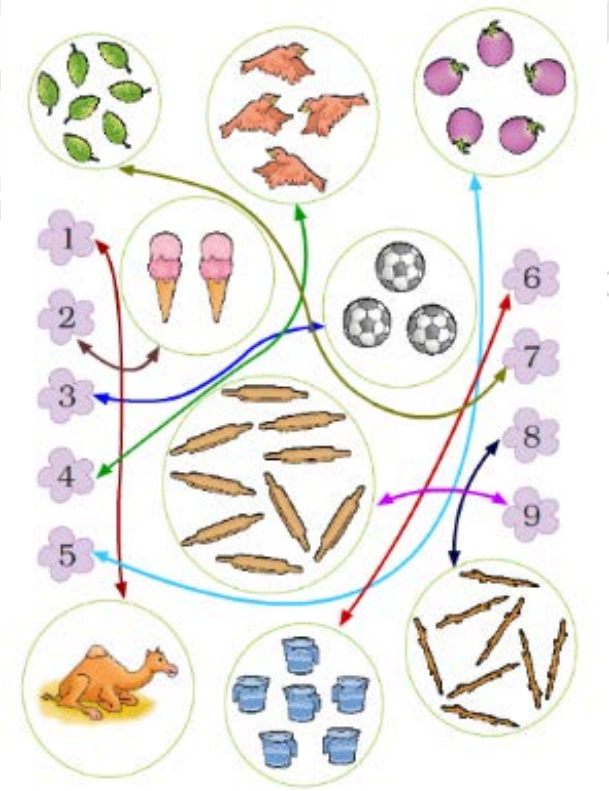

Q.20 Colour the picture

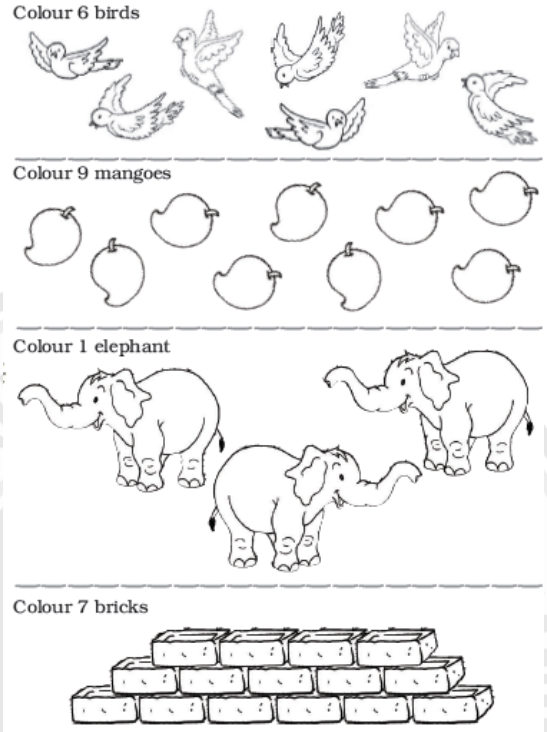

Ans.

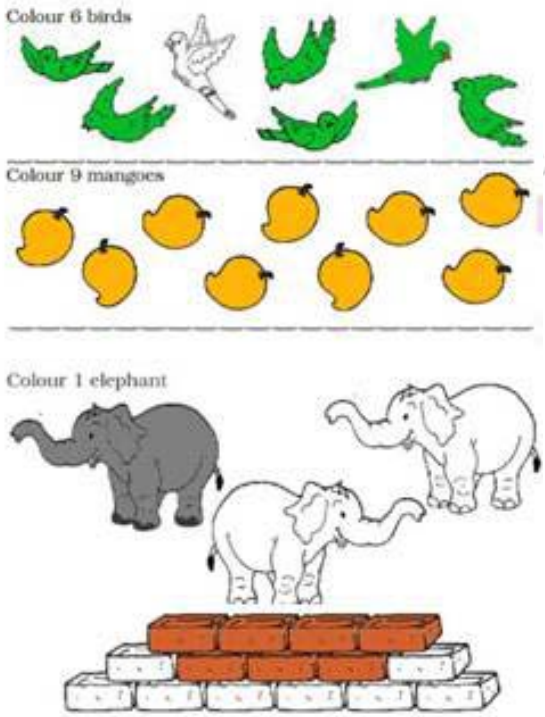

Q.21

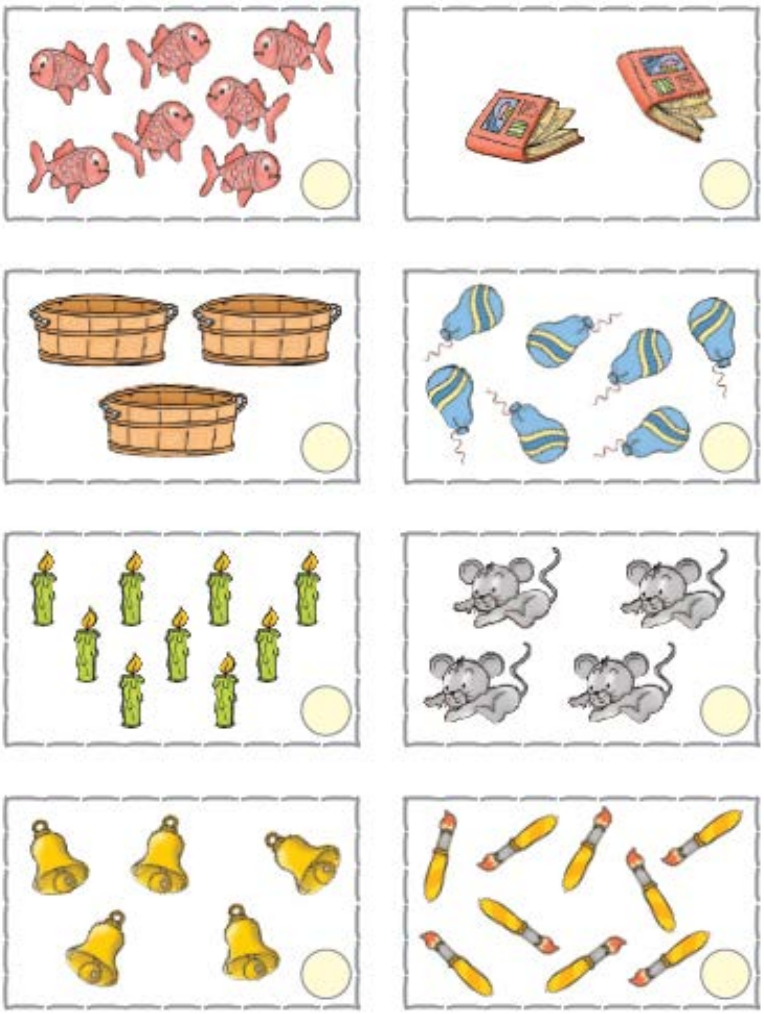

Name these things and write their number in the circle

DEPARTMENT OF
Government of Manipur

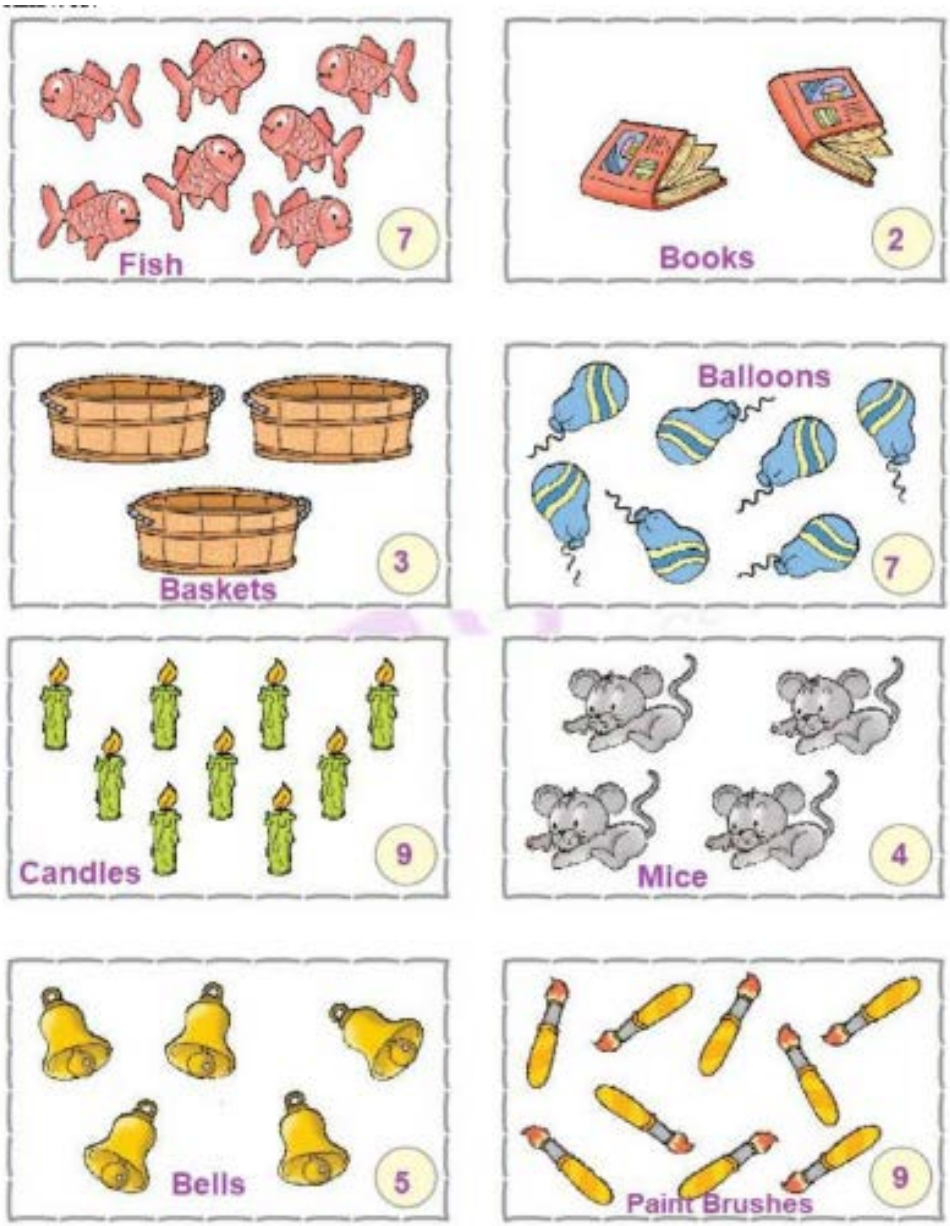

Ans.

Fish
7
Books
2
Baskets
3
Balloons
7
Candles
9
Mice
4
Bells
5
Paint Brushes
9

Q.22

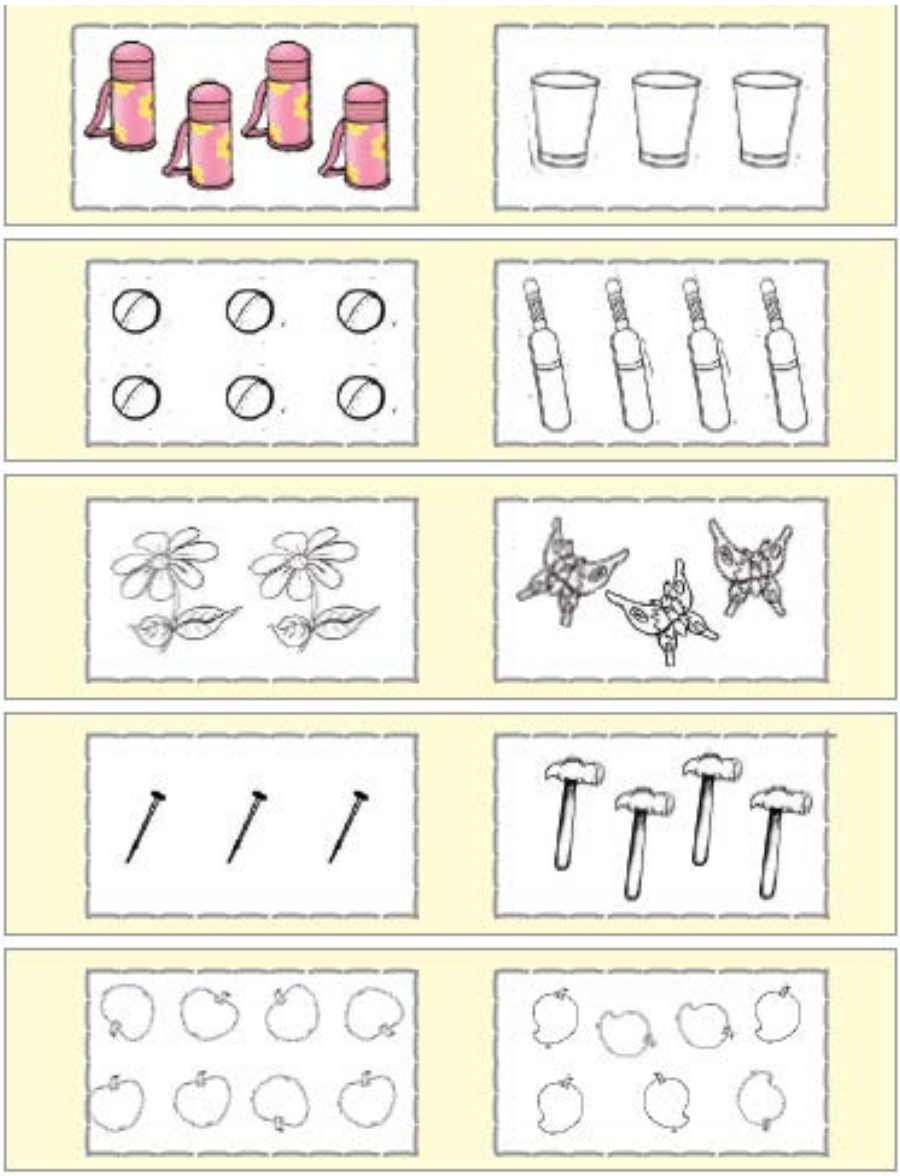

Colour the collection which has more objects.

DEPARTMENT
Government of Manipur

Ans.

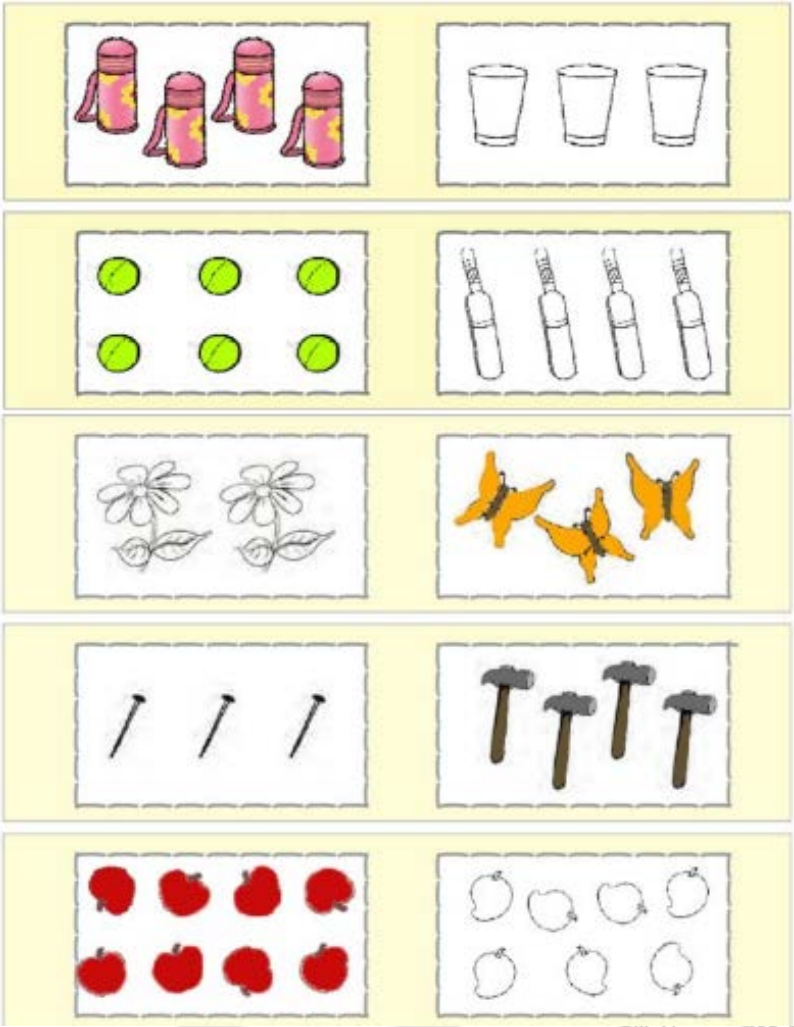

DEPARTMENT OF EDUCATION (S)
Government of Manipur

Q.23

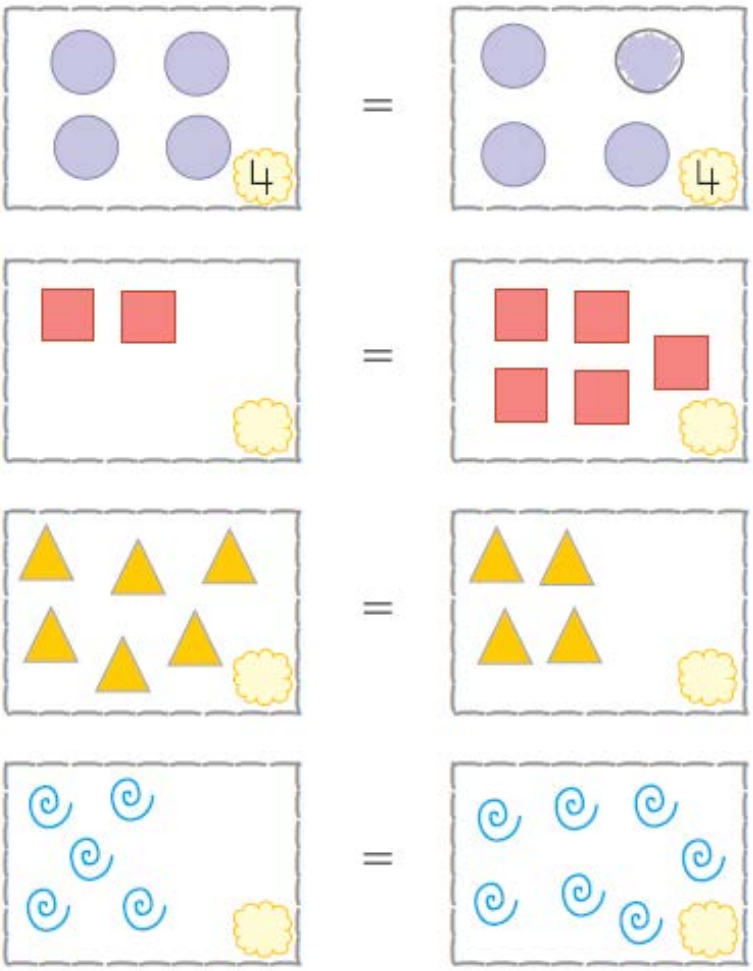

Make the collection equal

DEPARTMENT OF EDUCATION (S)
Government of Manipur

Ans.

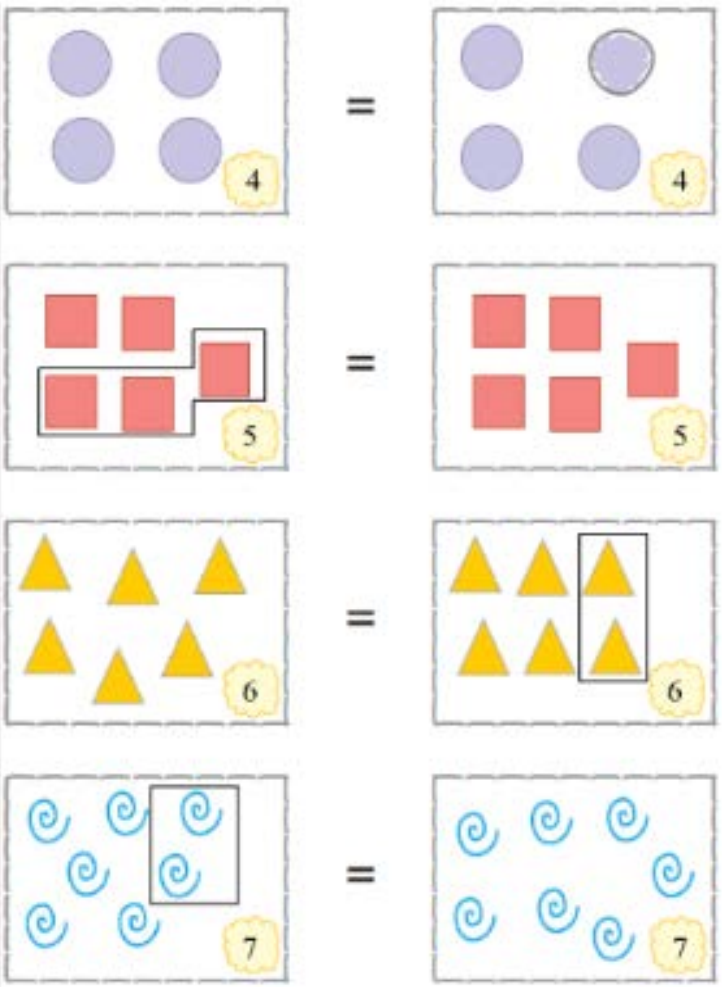

DEPARTMENT OF EDUCATION (S)
Government of Manipur

Q.24 Join in order

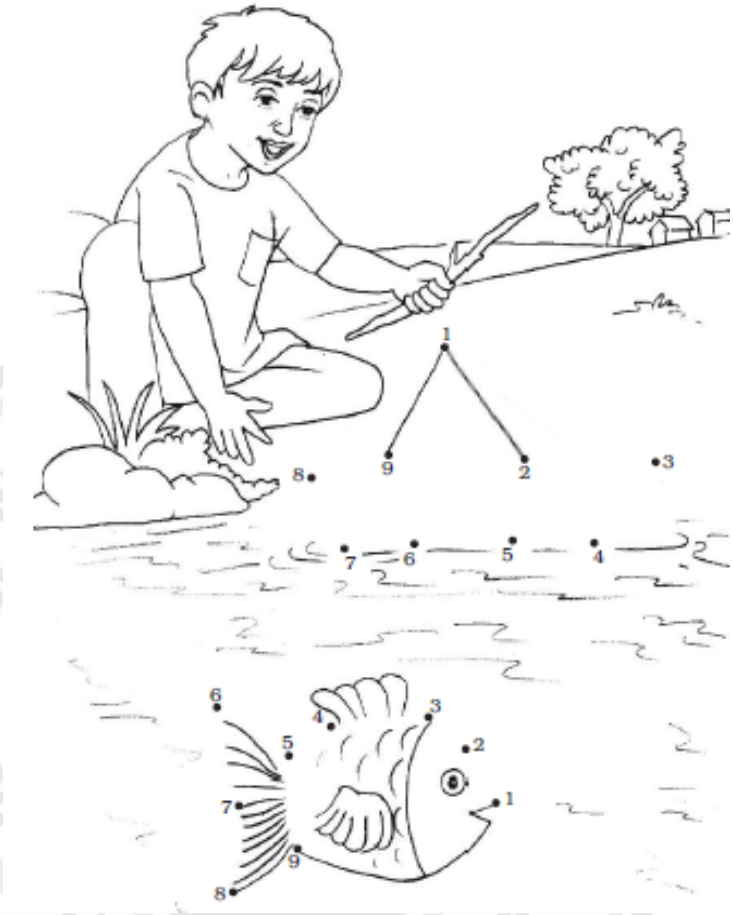

Ans.

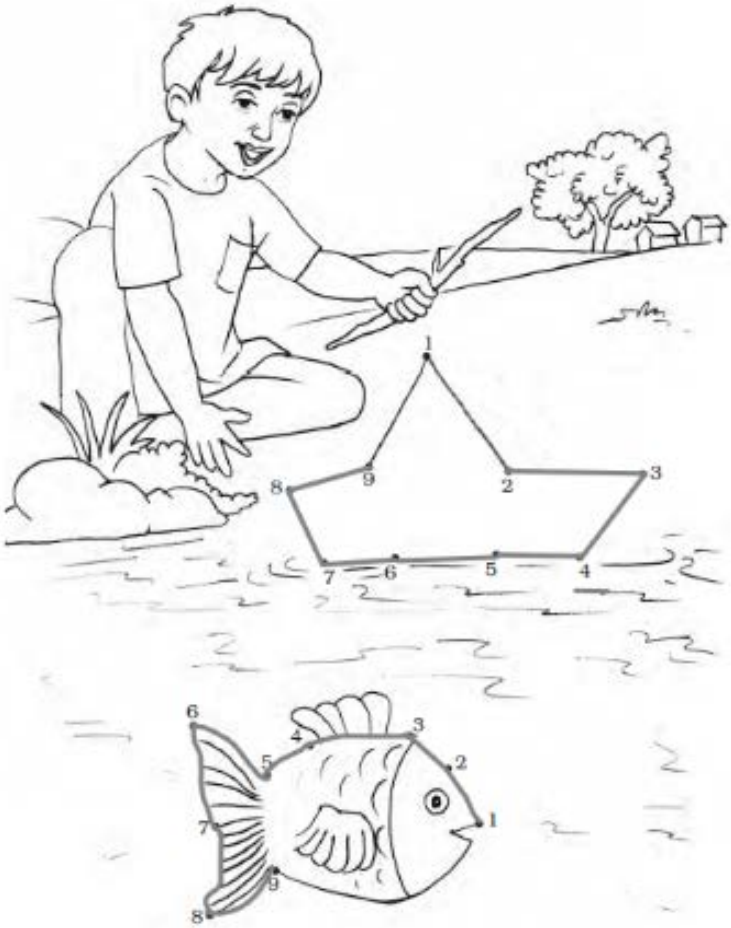

BOARD OF SECONDARY EDUCATION, MANIPUR
विद्यामृतमश्नुते
DEPARTMENT OF EDUCATION (S)
Government of Manipur

Q.25 Write the missing number

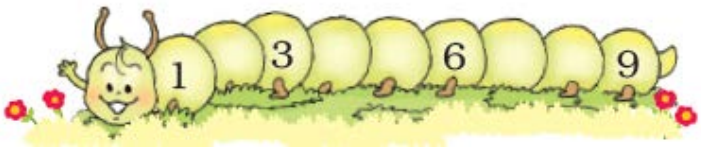

Ans.

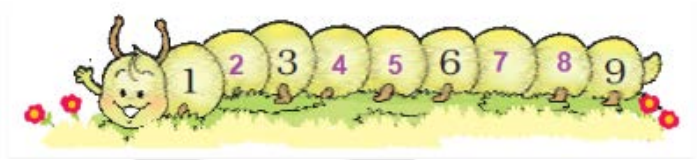
1
2
3
4
5
6
7
8
9

Q. 26

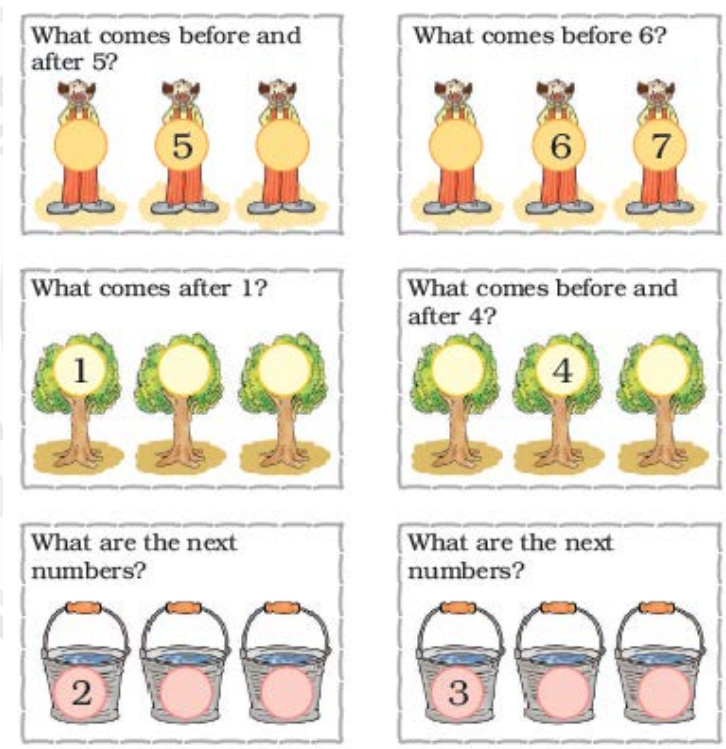
What comes before and after 5?
5
What comes before 6?
6
7
What comes after 1?
1
What comes before and after 4?
4
What are the next numbers?
2
What are the next numbers?
3

Ans.

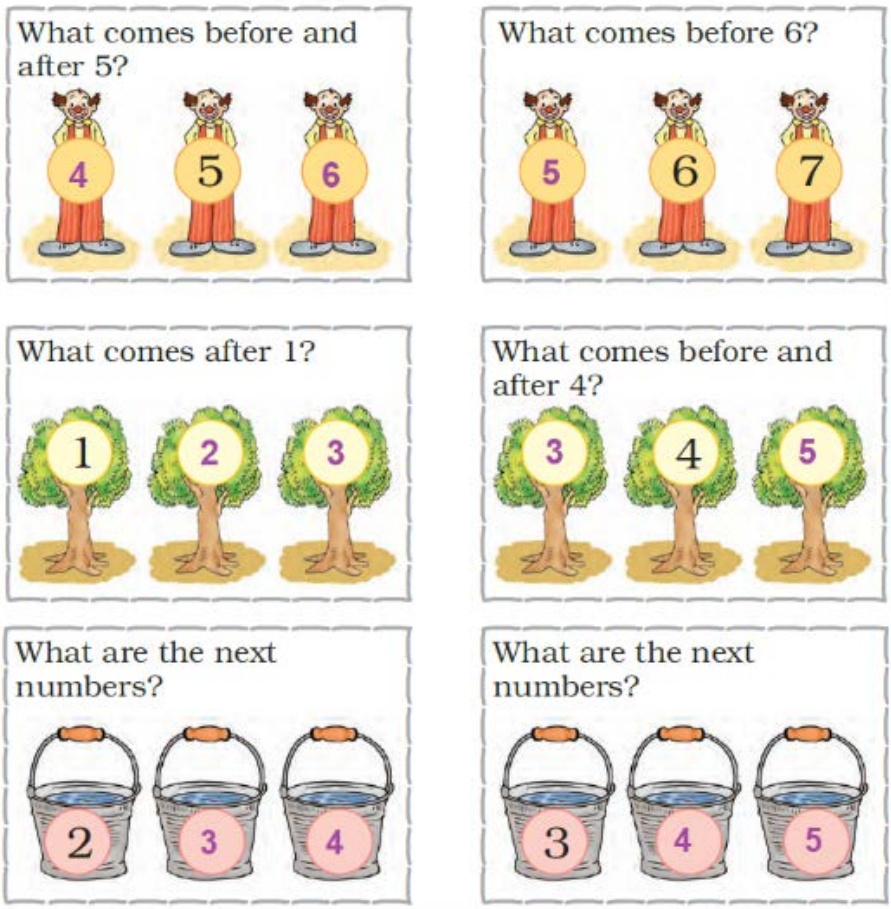

DEPARTMENT OF EDUCATION (S)
Government of Manipur

Q.27

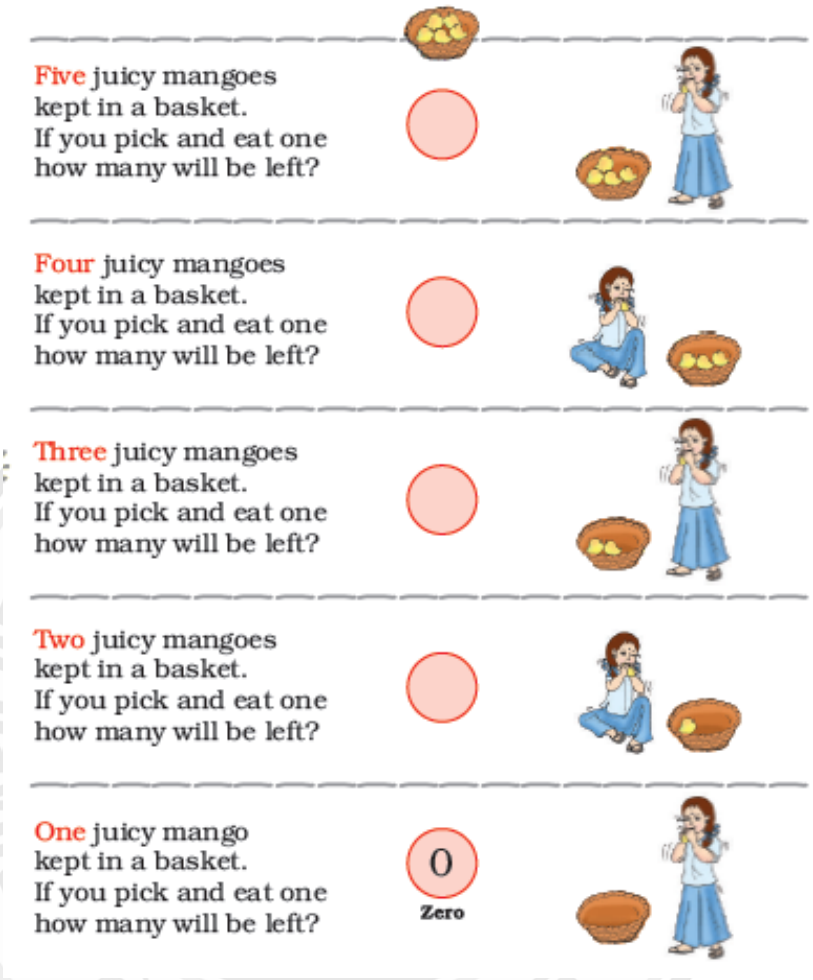

Zero

DEPARTMENT OF EDUCATION (S)
Government of Manipur

Ans.

Five juicy mangoes
kept in a basket.
If you pick and eat one
how many will be left?

4

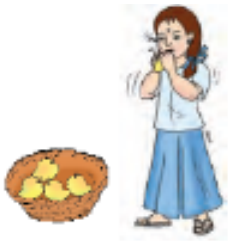

Four juicy mangoes
kept in a basket.
If you pick and eat one
how many will be left?

3

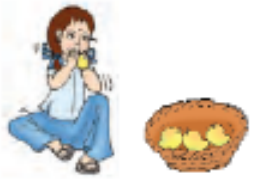

Three juicy mangoes
kept in a basket.
If you pick and eat one
how many will be left?

2

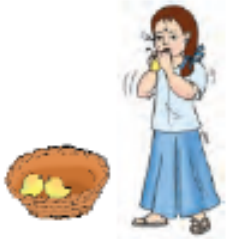

Two juicy mangoes
kept in a basket.
If you pick and eat one
how many will be left?

1

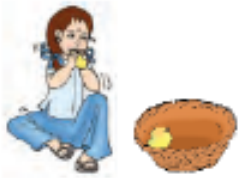

One juicy mango
kept in a basket.
If you pick and eat one
how many will be left?

0

Zero

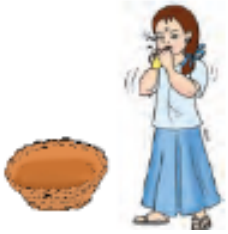

DEPAR
Government of

Q.28

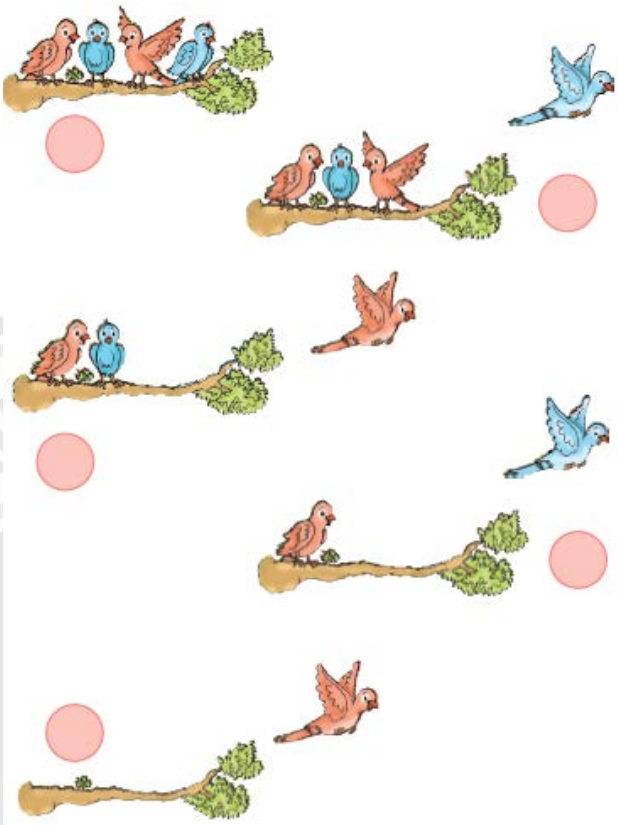

Count and write the number of birds on the branch

BOARD OF SECO
विद्यामृतमश्नुते
DEPARTMENT OF EDUCATION (S)
Government of Manipur

Ans.

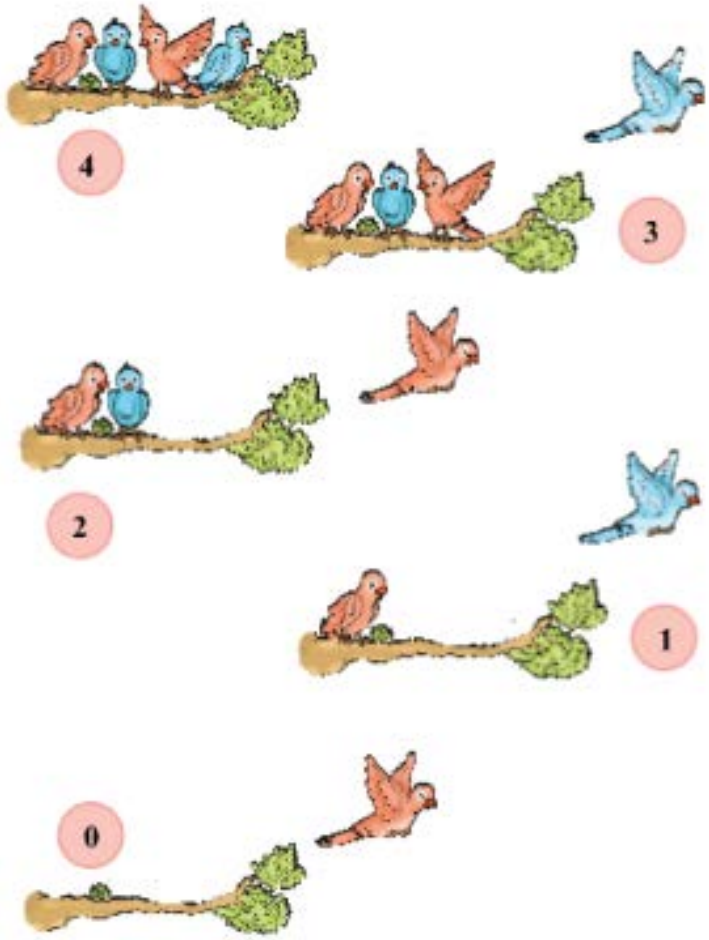

DEPARTMENT OF EDUCATION (S)
Government of Manipur

Q.29 How many in the cage

How many in the cage.

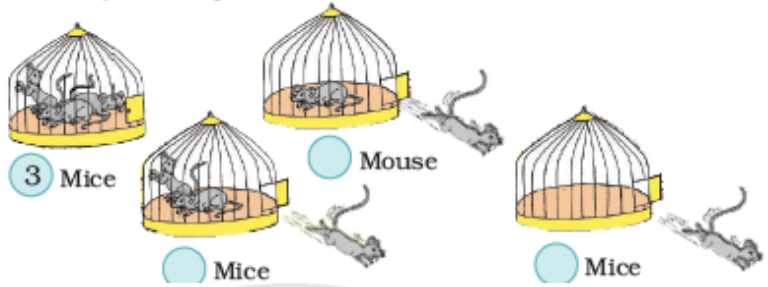

Ans.

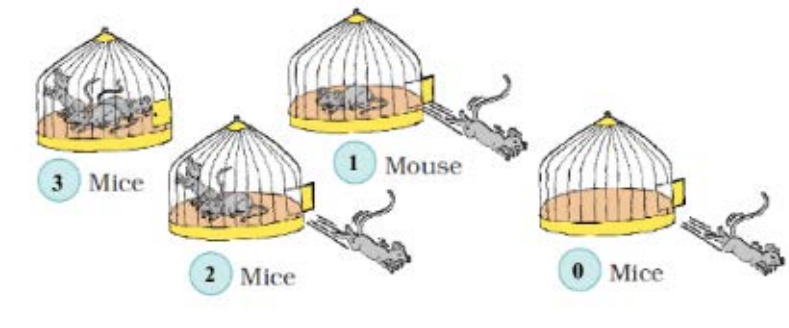

Q.30 How many balloons in the hand

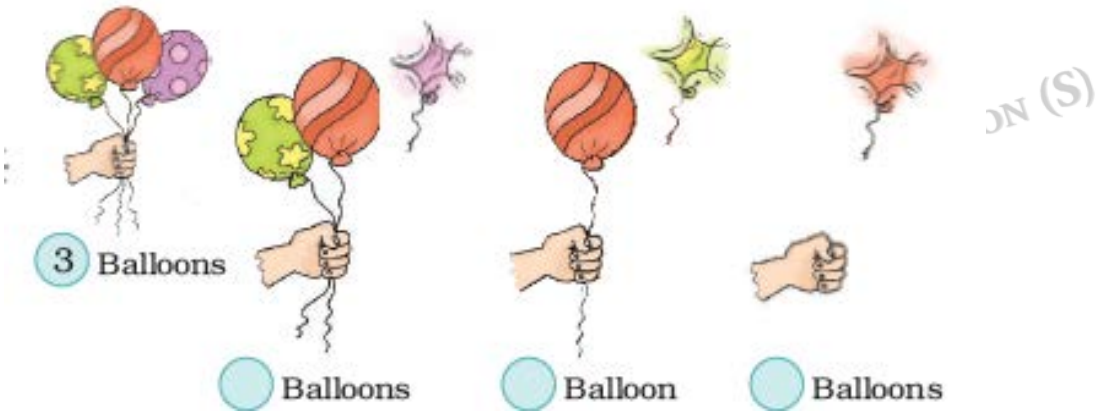

Ans.

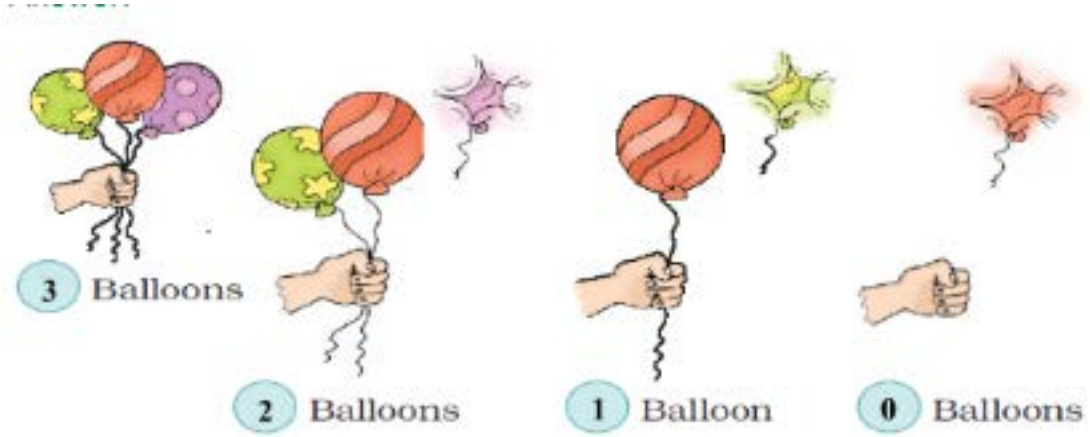

Q.31 Zero

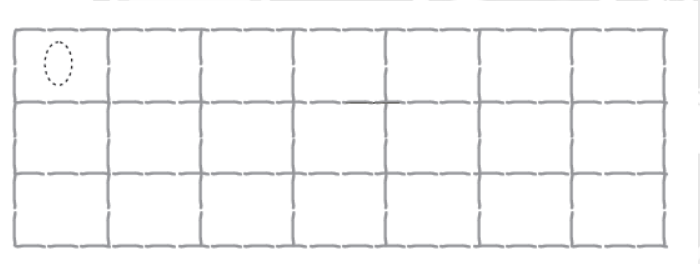

Ans.

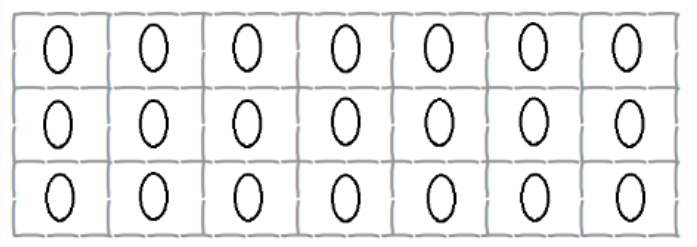