UNIT XI
OUTLINE MAP OF INDIA

EXERCISE ON DRAWING THE OUTLINE MAP OF INDIA AND FILLING DETAILS THEREIN

SOLUTIONS

TEXTUAL QUESTIONS & ANSWERS

MAP SKILLS

Draw a full page outline map of India and insert therein the following:

Q.No.1.

(a)

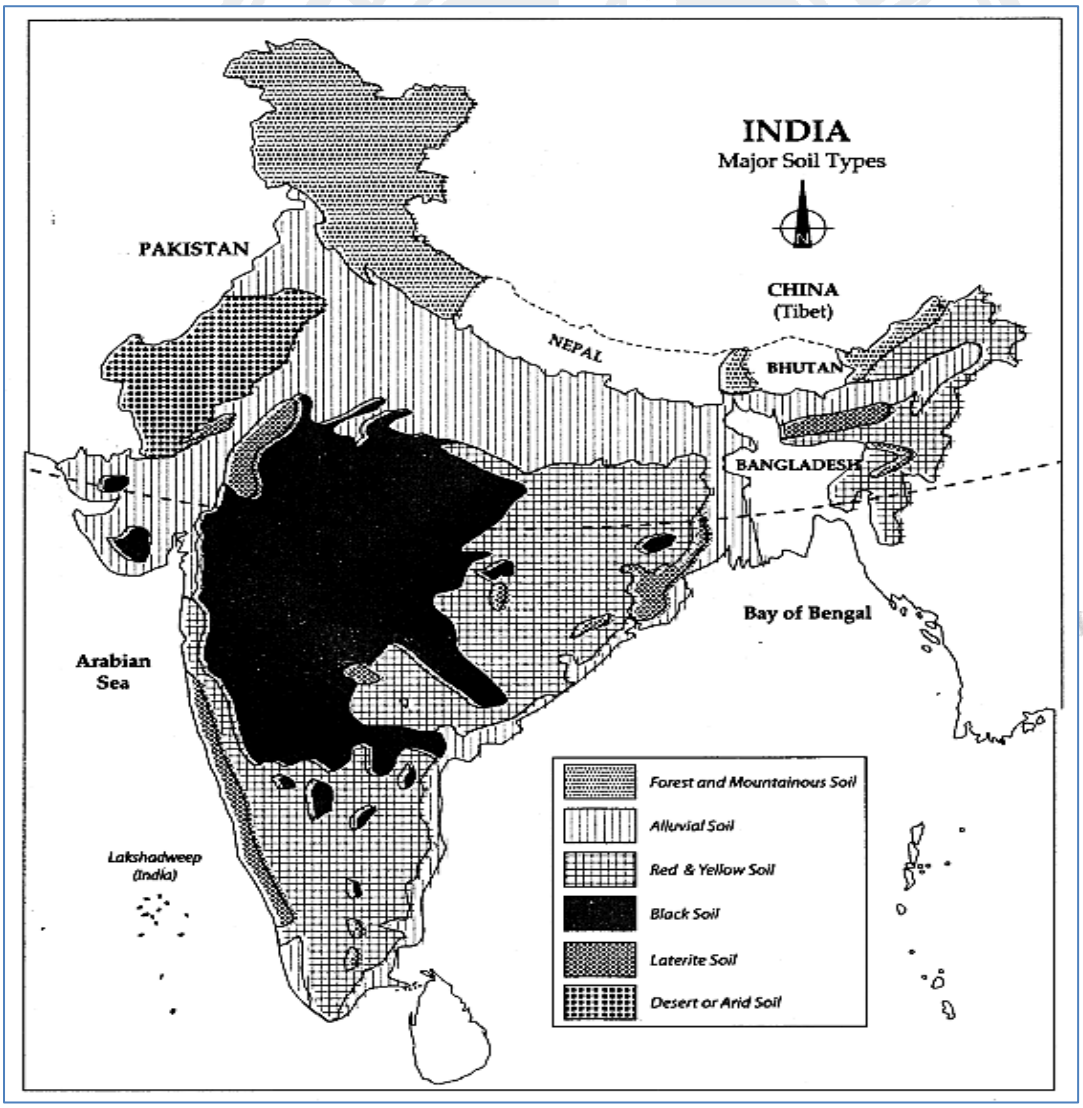

Areas of black soil

Ans: North-West Deccan Plateau, Maharashtra, Madhya Pradesh, Chhattisgarh, Andhra Pradesh and Karnataka

Q.No.1. Ans: (contd)

(b)

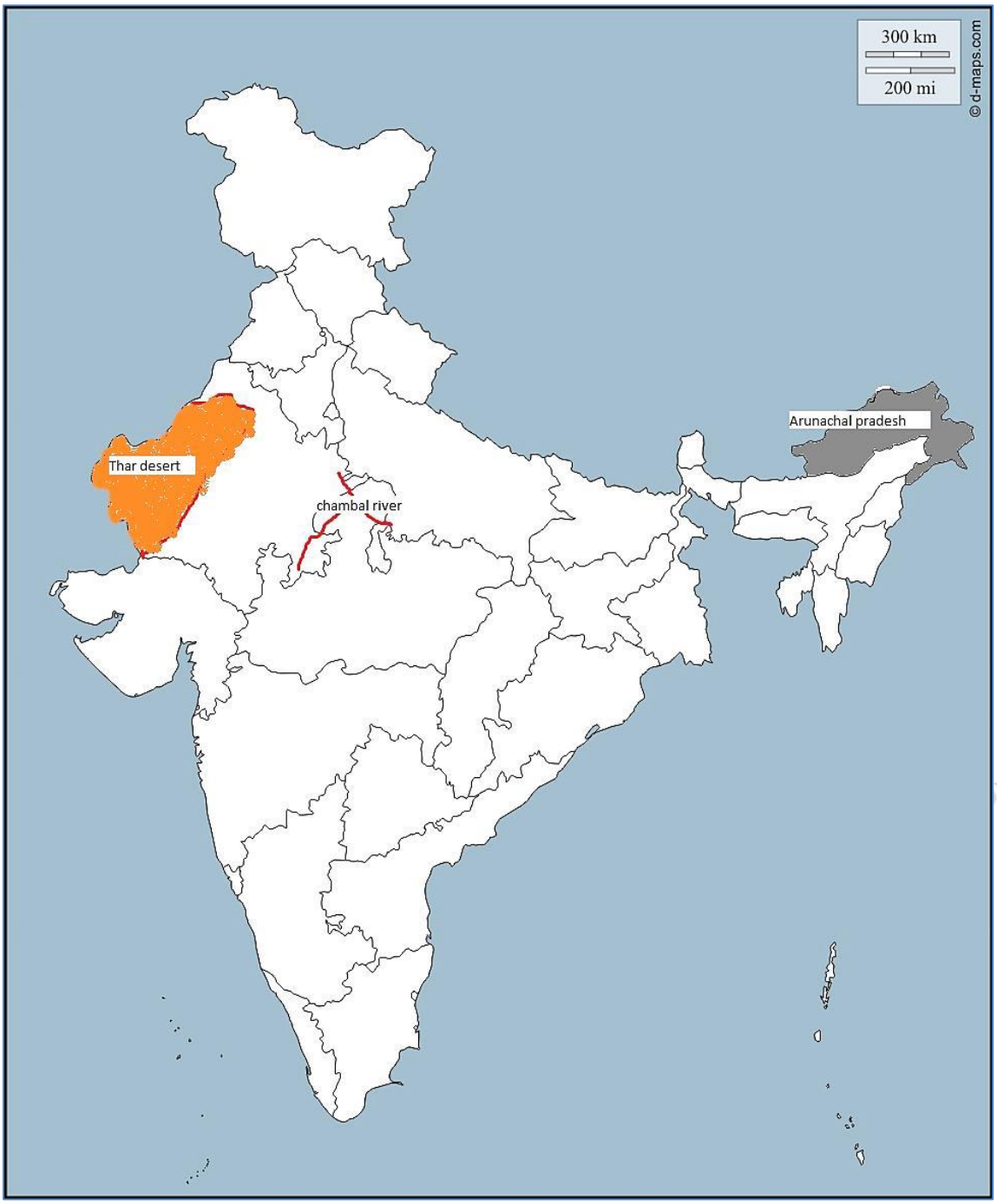

Chambal river - **Ans: Running through Madhya Pradesh and Rajasthan**
(c) One state in the north east where red soil occurs - **Ans: Arunachal pradesh**
(d) Thar desert - **Ans: Western Rajasthan**

Q. No. 2.

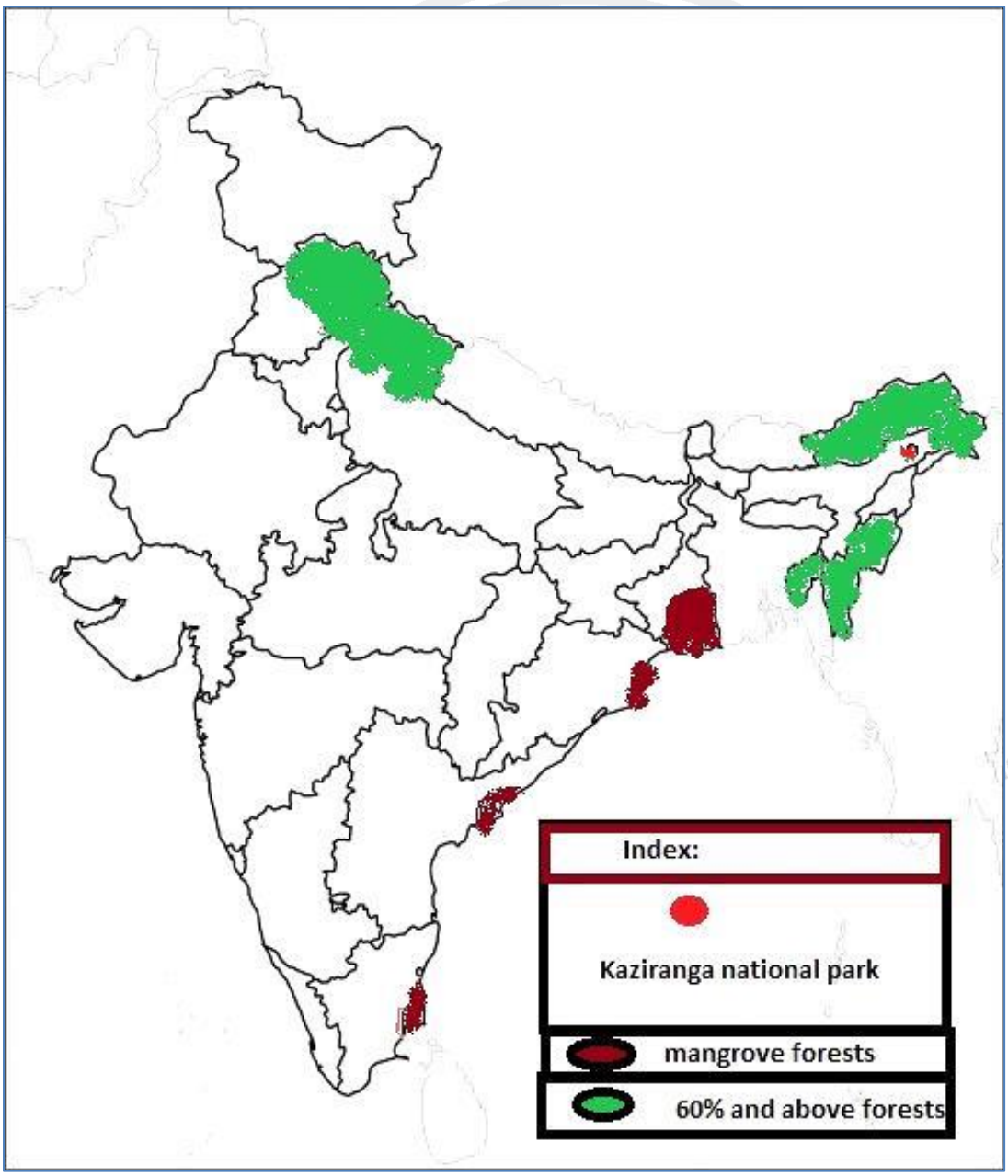

(a) Kaziranga National park - **Ans: Assam**

(b) Nilgiri Bioreserve - **Ans: Encompasses the states of Tamil Nadu, Karnataka and Kerala**

(c) States with 60% and above forest areas - **Ans: Manipur, Arunachal Pradesh, Himachal Pradesh, tripura, Uttarakhand, Mizoram,Andaman and nicobar islands**

(d) Areas of mangrove forest - **Ans; deltas of Ganga and Brahmaputra.**

Q. No. 3.

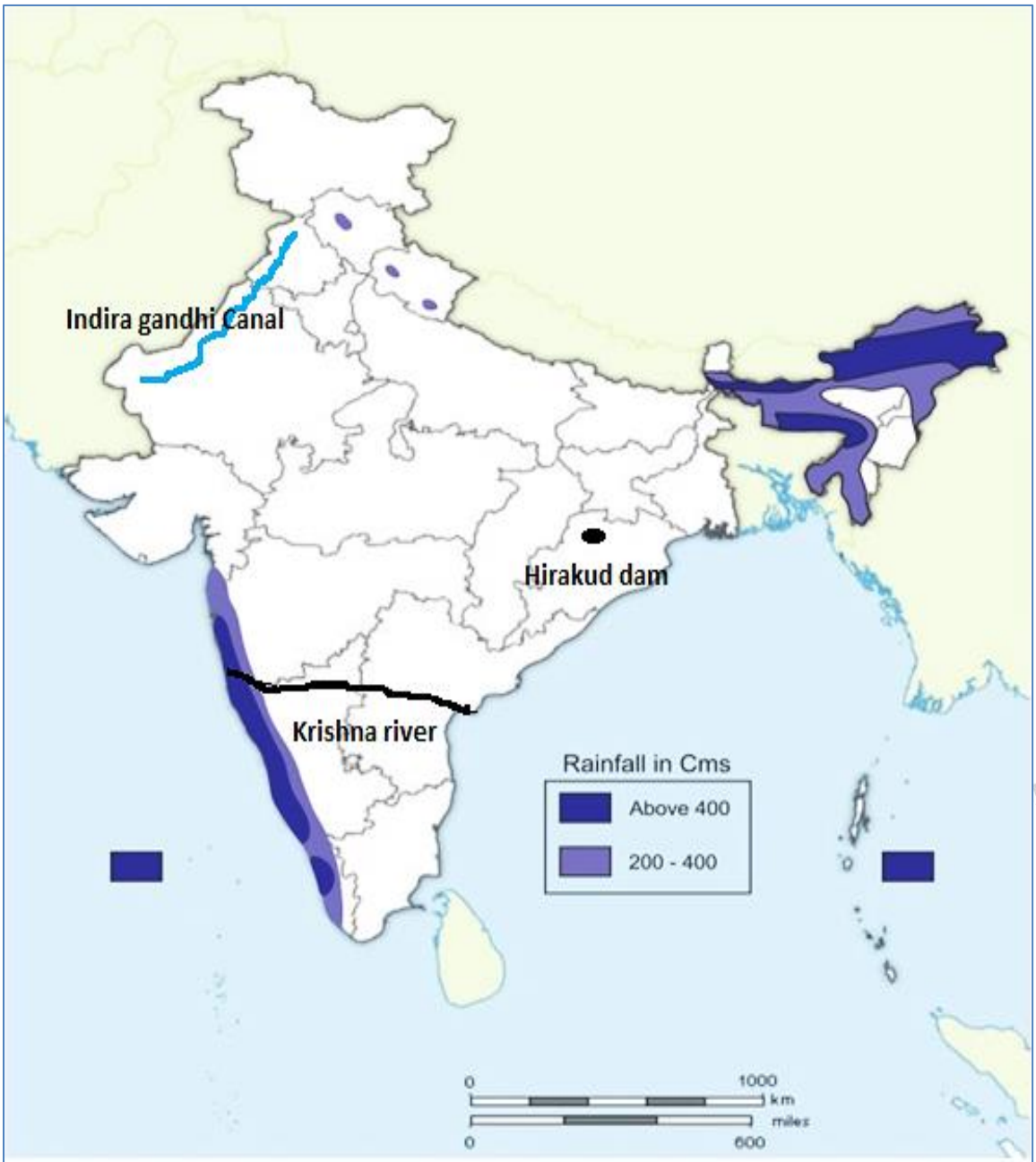

(a) Hirakud dam: **Ans: Odisha**
(b) Areas of Heavy Rainfalls: **Ans: Western slopes of Western Ghats, N.E. region.**
(c) Krishna River: **Ans: Flows through Maharashtra, Telangana, Karnataka, Andhra Pradesh.**
(d) Indira Gandhi Canal: **Ans: Western Rajasthan**

Regions receiving 200-400 cm and above 400 cm of rainfall.

Q. No. 4.

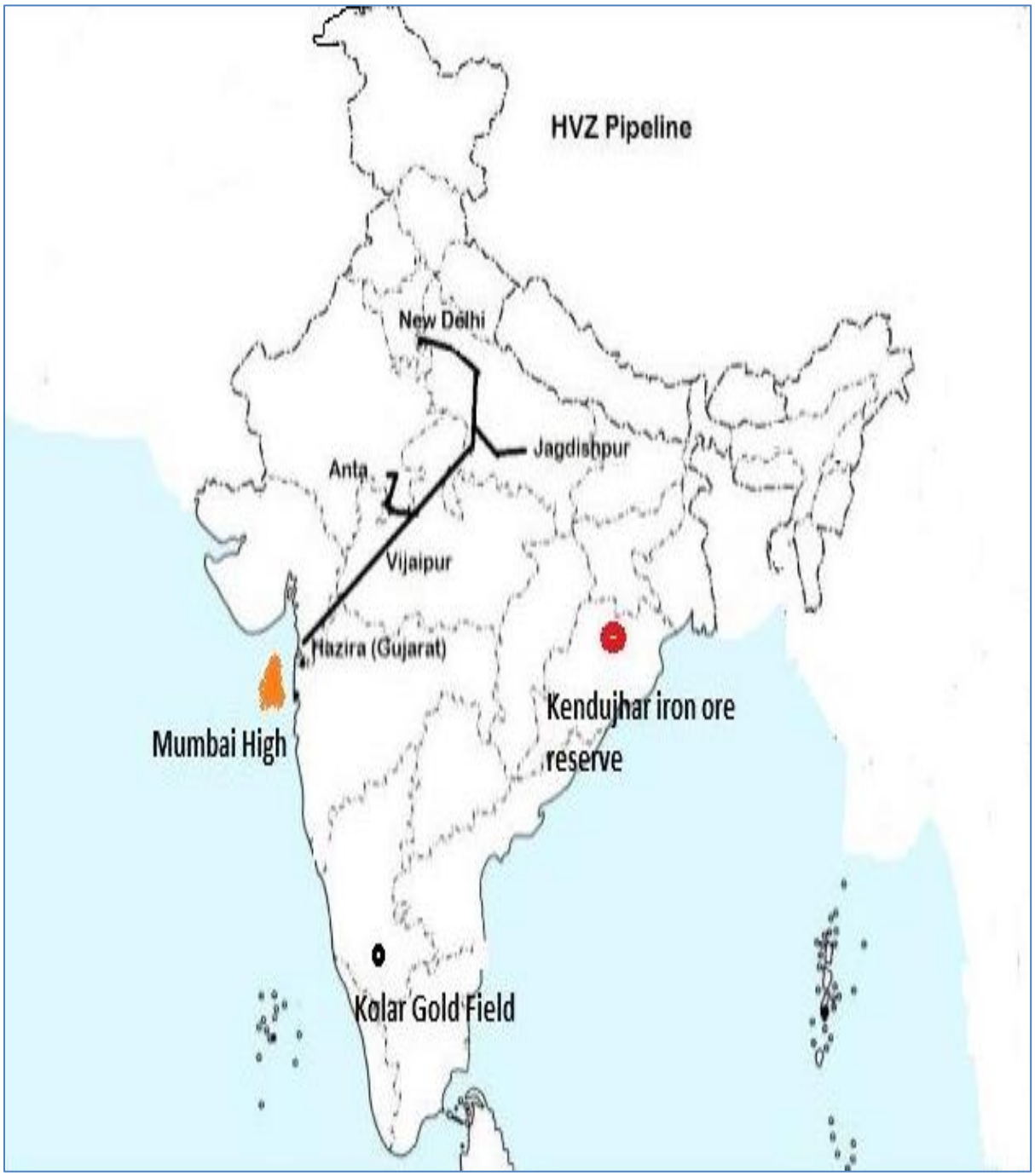

(a) One iron ore producing region - Ans: Kendujhar iron ore reserve in Odisha.
(b) Mumbai High - Ans: Western offshore area in Arabian Sea.
(c) Hajira-Vijaipur-Jagishpur Gas Pipeline
(d) Kolar Gold Field - Ans: Karnataka

(S)

Q.No. 5.

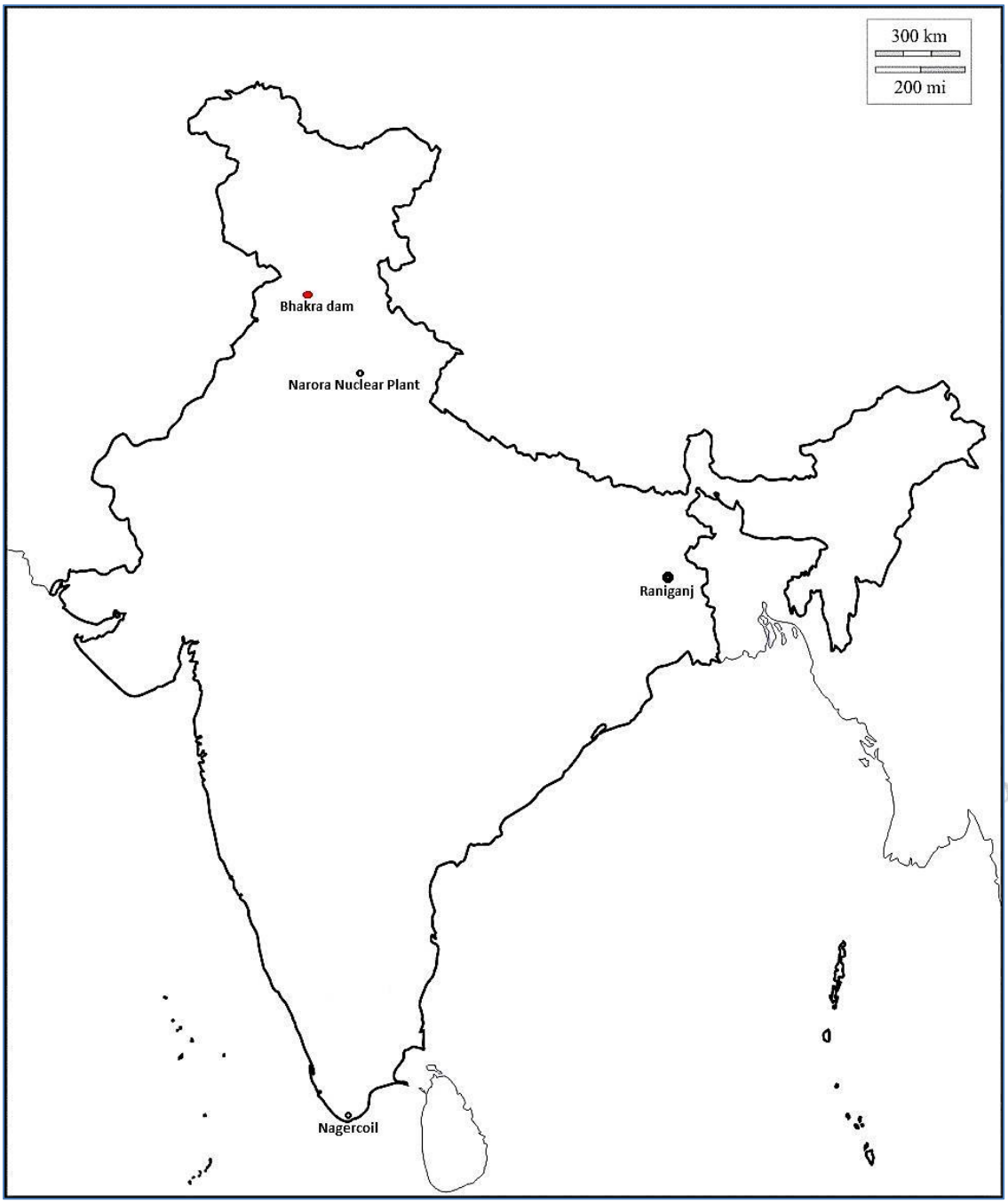

(a) Narora Nuclear Power Plant - Ans: Uttar Pradesh
(b) Nagercoil - Ans: Tamil Nadu (Wind Mills)
(c) Bhakra dam - Ans: Punjab
(d) Raniganj - Ans: West Bengal

Q.No.6.

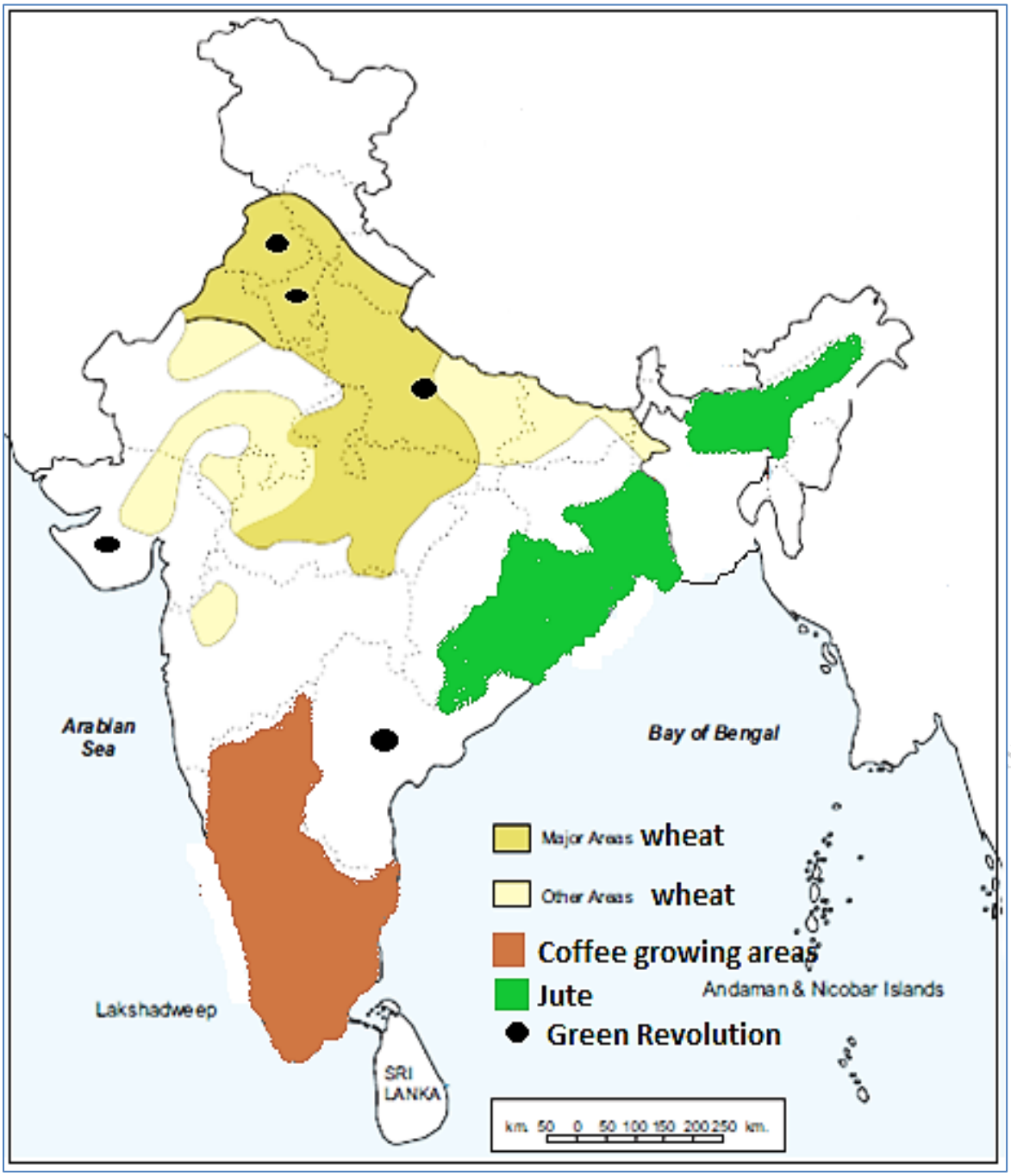

(a) **Coffee growing regions Ans: Karnataka and Kerala and Tamil Nadu**
(b) **Wheat growing regions Ans: The Ganga-Satluj Plains, the Deccan black soil regions, Uttar Pradesh, Punjab, Haryana, Rajasthan and Madhya Pradesh.**
(c) **Jute producing areas Ans: West Bengal, Assam, Odisha and Meghalaya.**
(d) **Areas of Green Revolution: Ans: Punjab, Haryana, Uttar Pradesh, Andhra Pradesh and Gujarat.**

Q. No. 7.

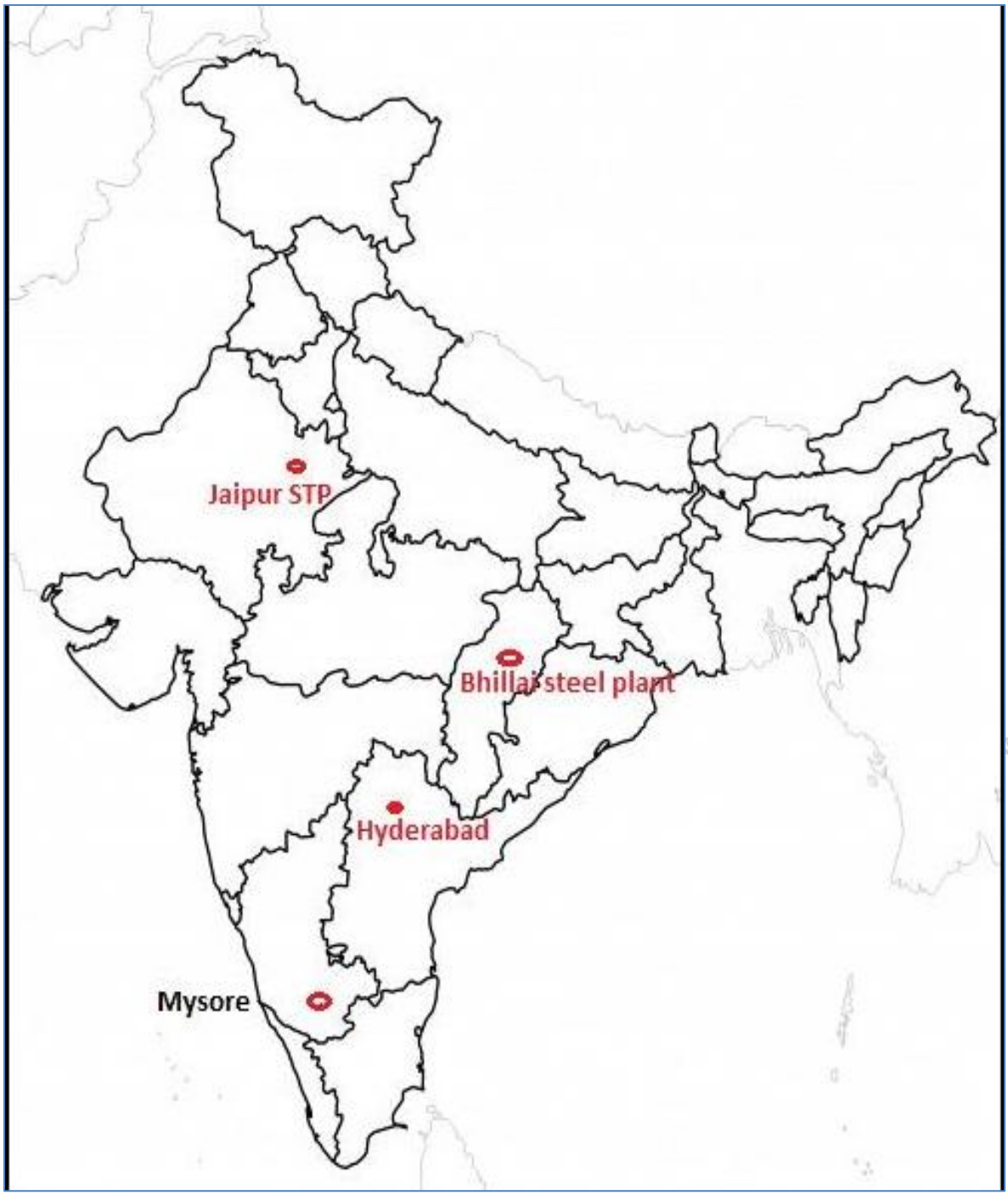

(a) One Silk Textile Industrial Centre - Ans: Mysore in Karnataka
(b) Bhilai Steel Plant - Ans: Chhattisgarh.
(c) Jaipur Software Technology Park : Ans: North east Rajasthan
(d) Hyderabad : Ans: Capital of Andhra Pradesh

Q. No.8.

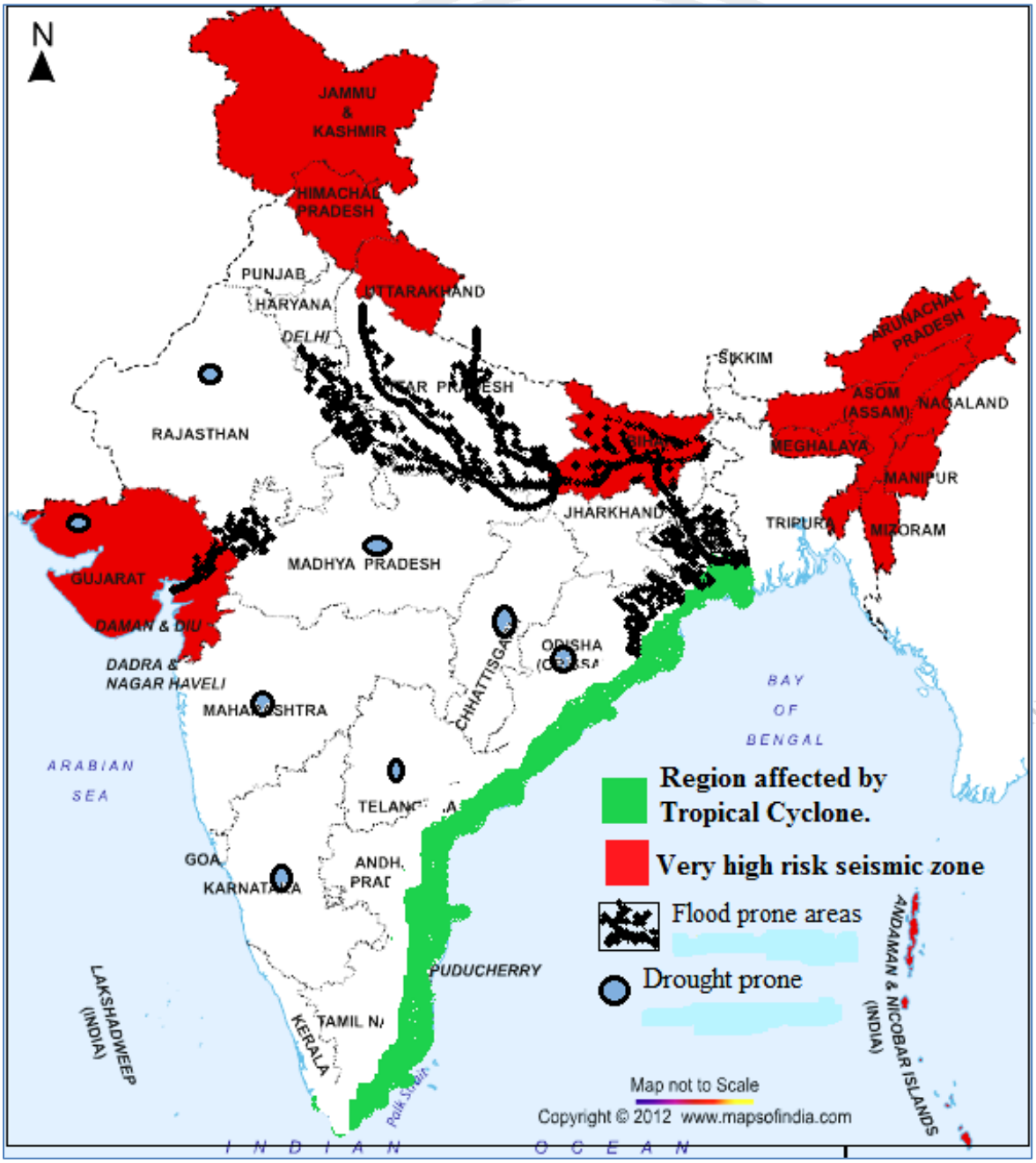

(a) Region affected by Tropical Cyclone - Ans: Eastern Coastal Plains
(b) Very high risk seismic zone - Ans: Foothills of the Himalayas, the North-Eastern States, the Ganga-Brahmaputra Basin, Gujarat, Kashmir
(c) Flood prone areas in North India - Ans: The Northern Plains, Bihar, Odisha
(d) Drought prone areas in the South - Ans: Rajasthan, Madhya Pradesh, Gujarat, Chhattisgarh, Odisha, Telangana, Maharashtra, Karnataka

Q.No. 9.

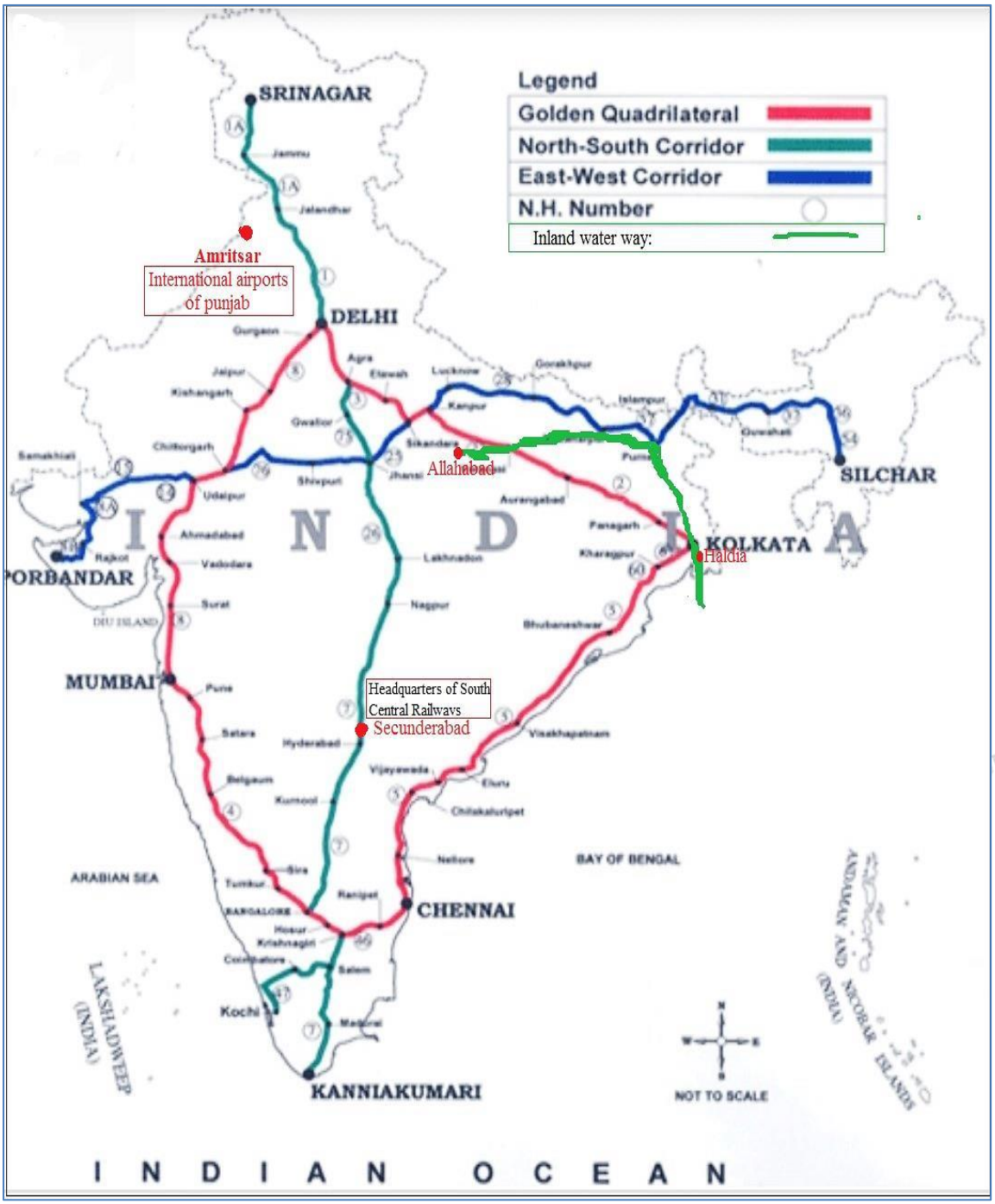

(a) East-West Corridor - Ans: Linking Porbandar and Silchar
(b) Inland Waterways between Allahabad and Haldia - Ans: U.P. linking West Bengal
(c) Headquarters of South Central Railways - Ans: Secunderabad
(d) International Airports of Punjab - Ans: Amritsar

Q.No. 10.

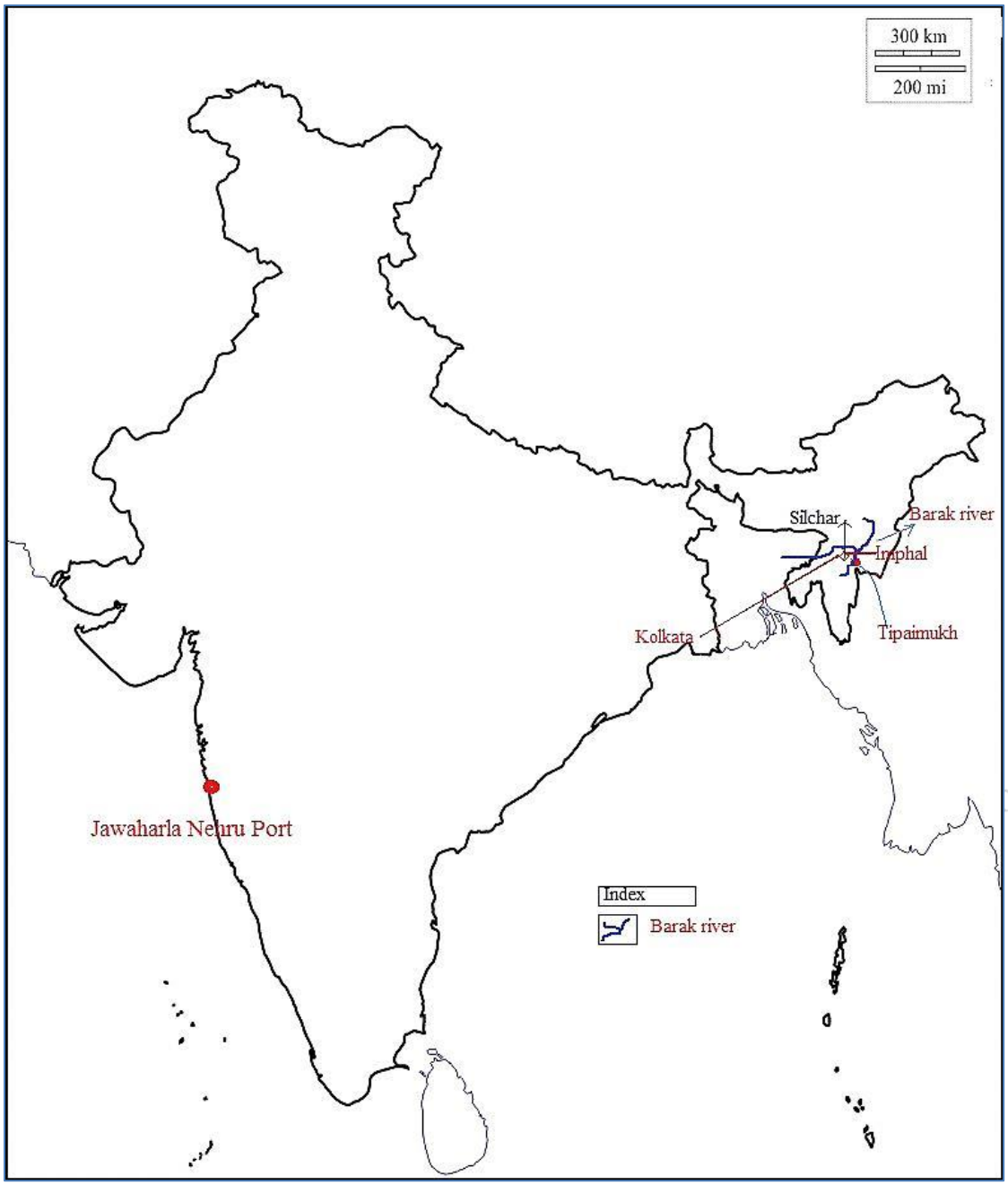

(a) Jawaharlal Nehru Port - Ans: East of Mumbai
(b) Barak river - Run through Manipur, Assam, Mizoram
(c) Timaipukh - Ans: located in South Western Hill regions of Manipur (India)
(d) Air route from Imphal to Kolkata via Silchar

****